Name: _____

Worksheet on Space-Themed Subtraction with Pictures up to 20

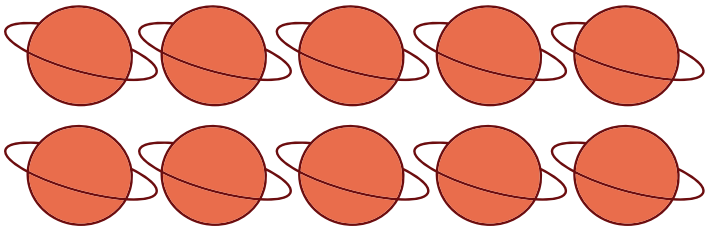

- 1 = 9

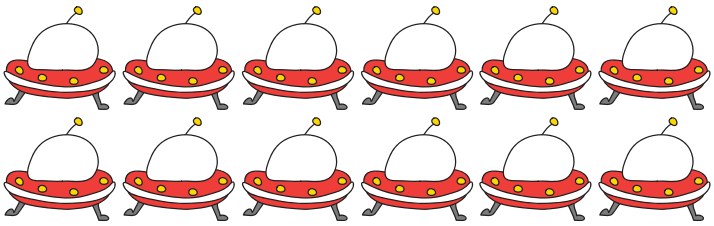

- 5 = ☐

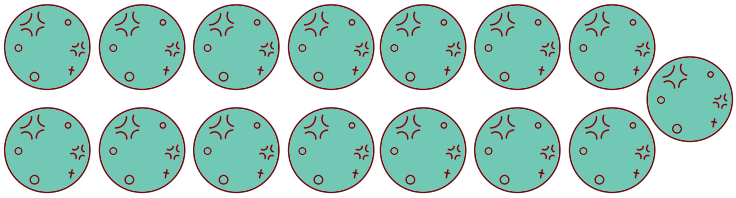

- 3 = ☐

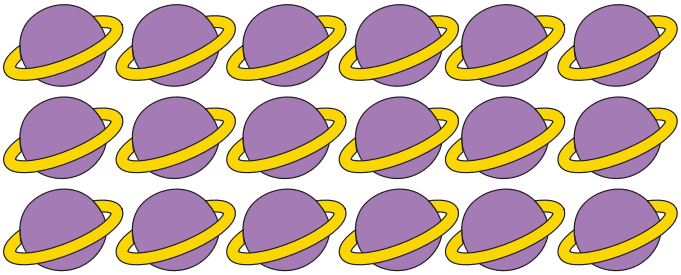

- 6 = ☐

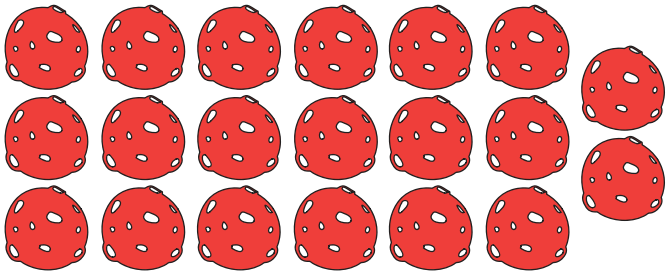

- 7 = ☐

Brainor Free Teaching Worksheets for Kids