Name: _____

Worksheet on Space-Themed Subtraction with Pictures up to 20

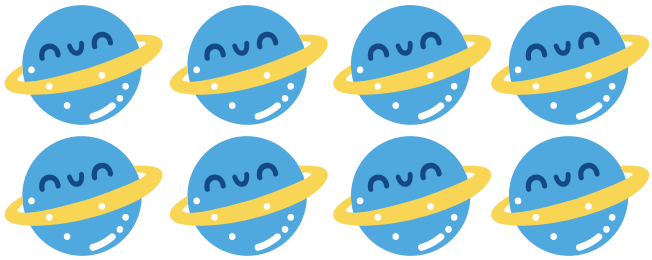

- 4 = ◯

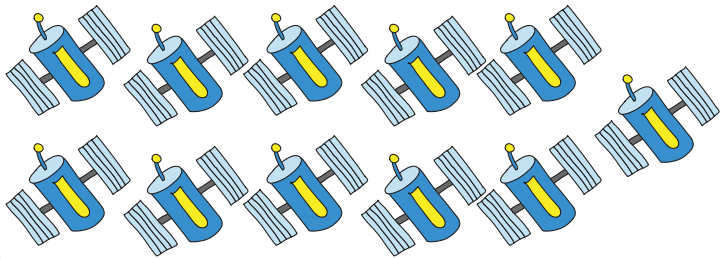

- 2 = ◯

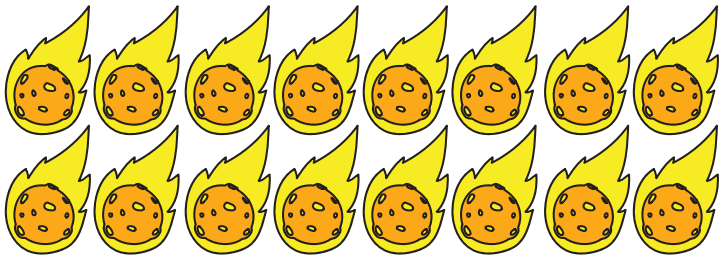

- 5 = ◯

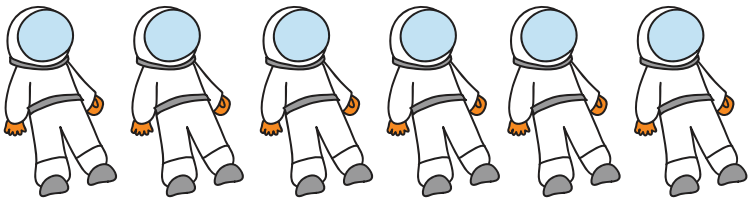

- 1 = ◯

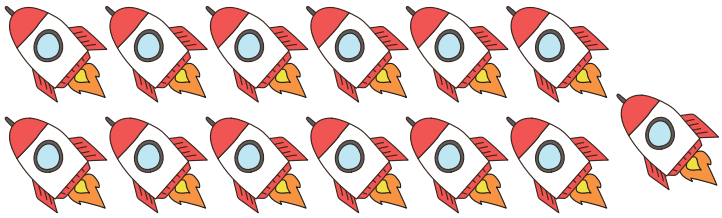

- 9 = ◯

Brainor Free Teaching Worksheets for Kids