Name: _____

Worksheet on Making Subtraction Sentence with Pictures up to 20

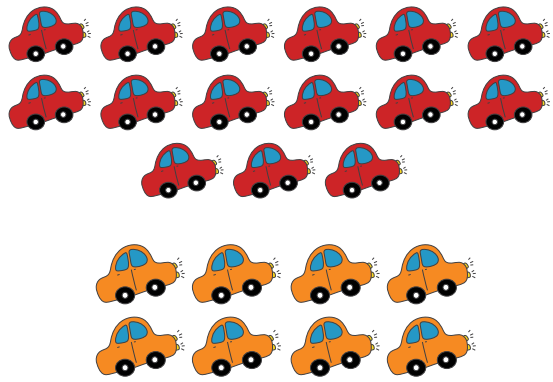

15 - 8 = 7

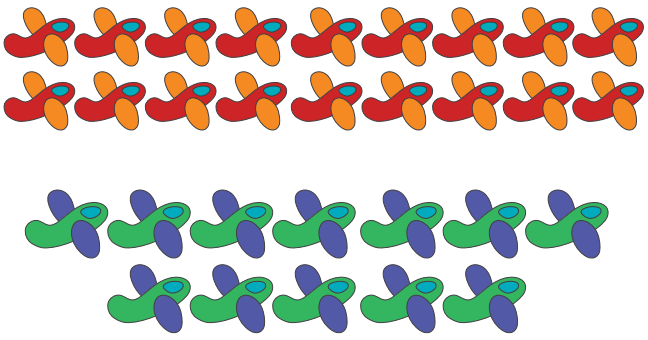

_____ - _____ = _____

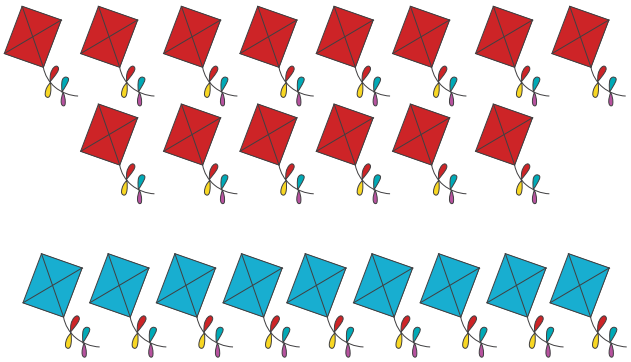

_____ - _____ = _____

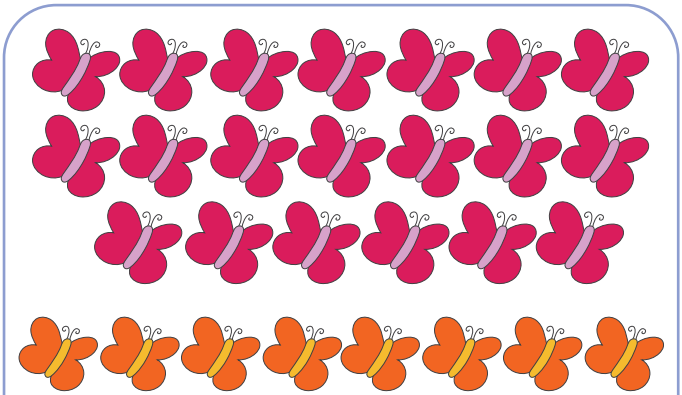

_____ - _____ = _____

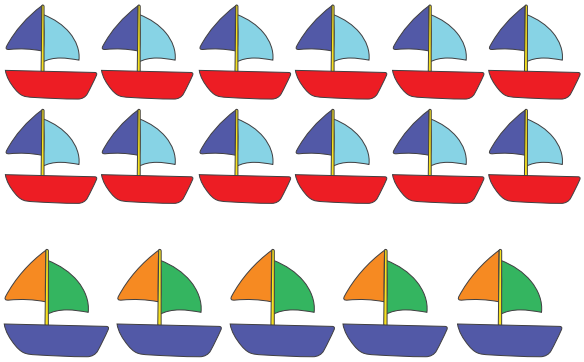

_____ - _____ = _____

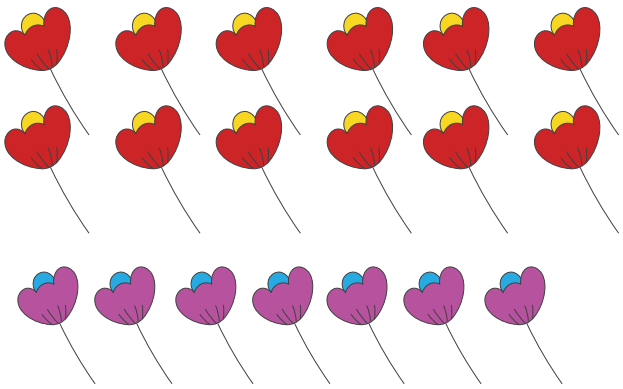

_____ - _____ = _____

Brainor Free Teaching Worksheets for Kids