Date:

Name:

Matching Clock to the Half Hours Worksheet

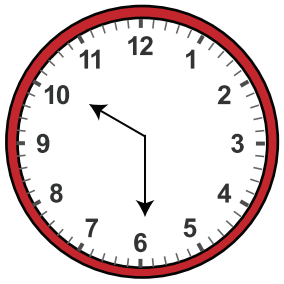

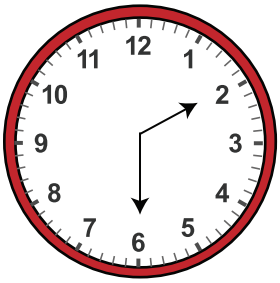

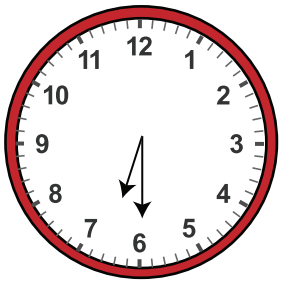

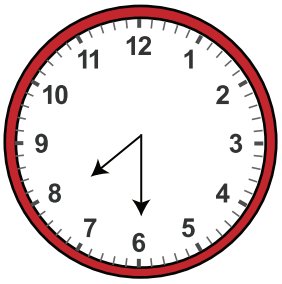

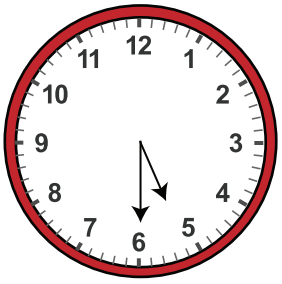

Draw a line to connect matching times

6:30

20:30

10:30

17:30

2:30