Date:

Name:

Drawing Hands of Clocks to the Half Hours Worksheet

Draw hands for each clock for the time given below:

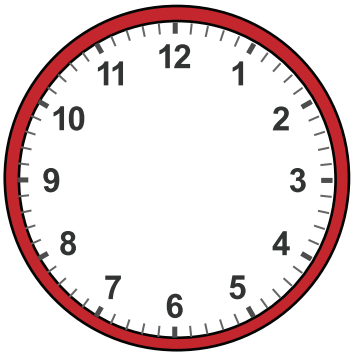

12:30

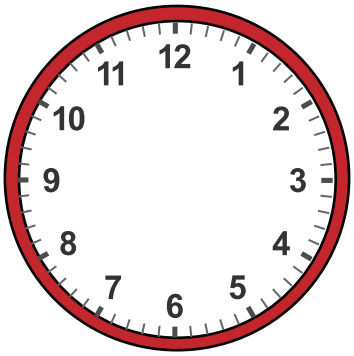

3:30

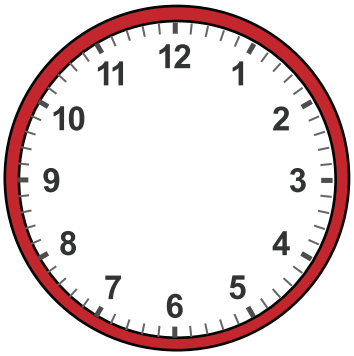

2:30

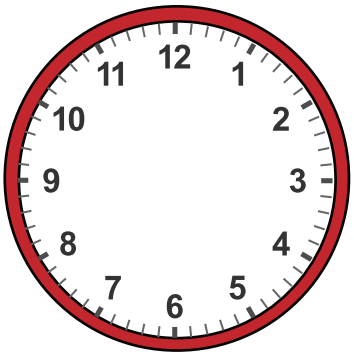

14:30

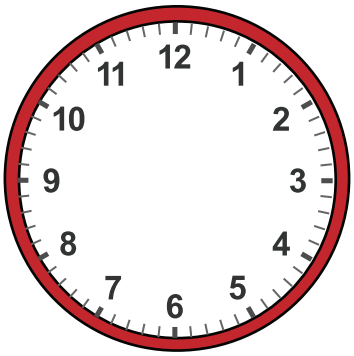

3:30

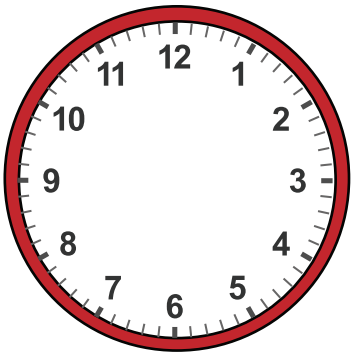

2:30

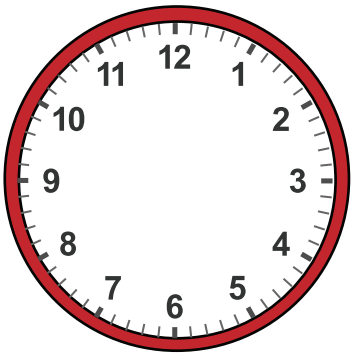

6:30

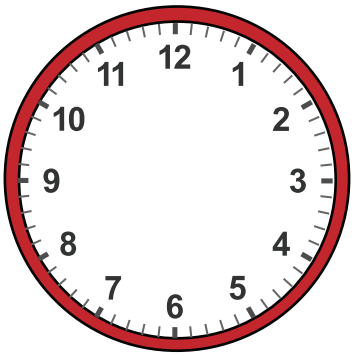

8:30

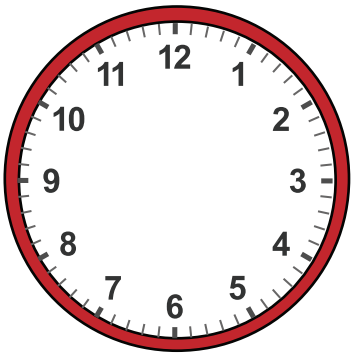

7:30