Date:

Name:

Drawing Hands of Clocks to the Half Hours Worksheet

Draw hands for each clock for the time given below:

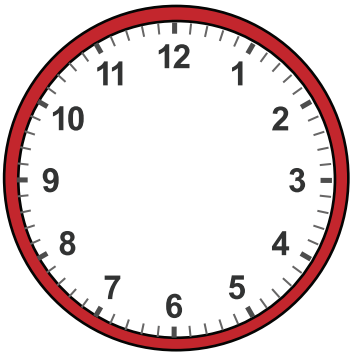

1:30

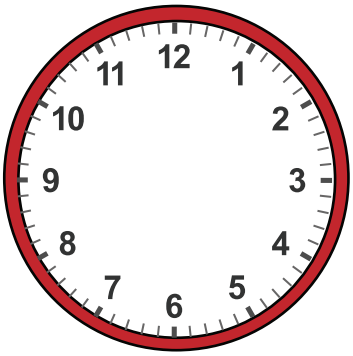

11:30

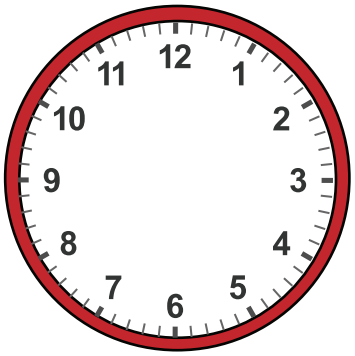

13:30

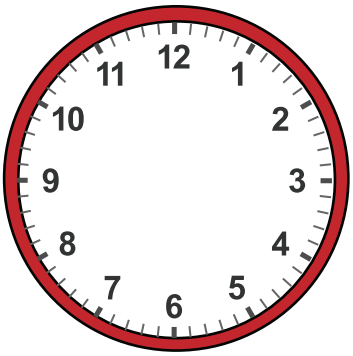

15:30

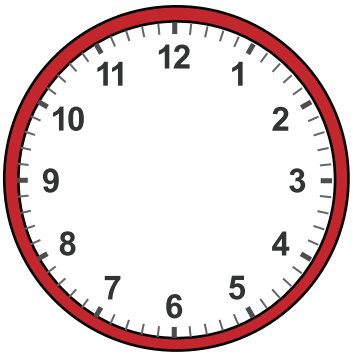

21:30

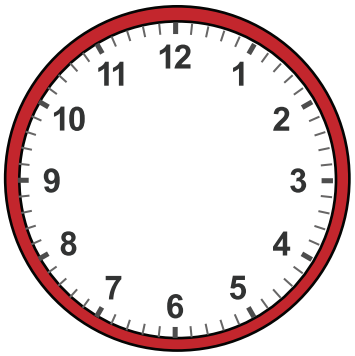

9:30

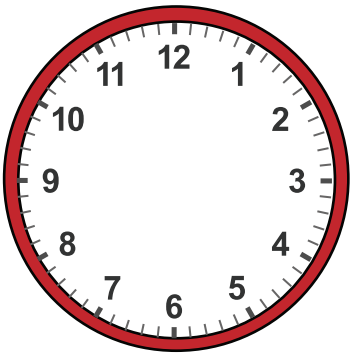

10:30

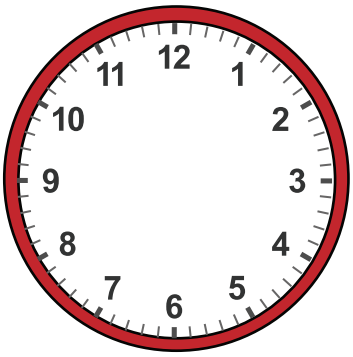

7:30

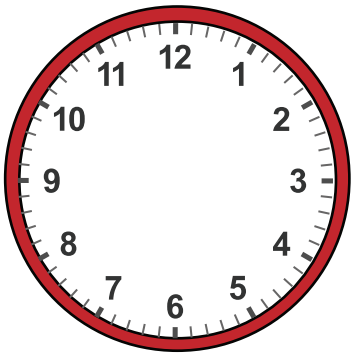

4:30