Date:

Name:

Drawing Hands of Clocks to the Half Hours Worksheet

Draw hands for each clock for the time given below:

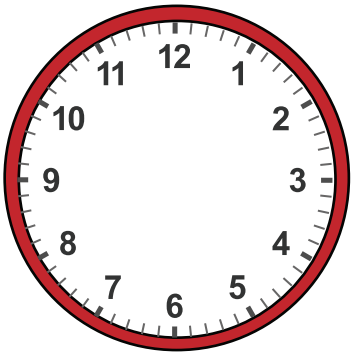

22:30

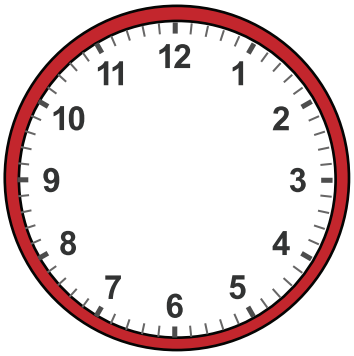

13:30

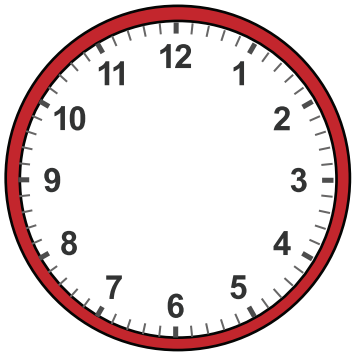

12:30

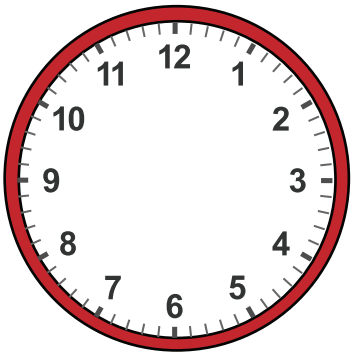

14:30

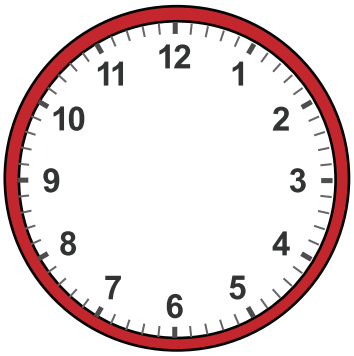

23:30

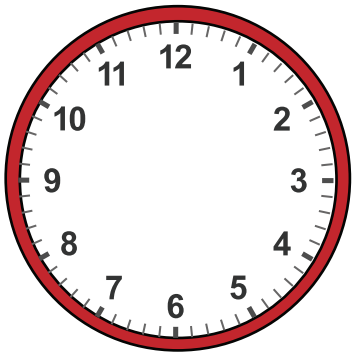

8:30

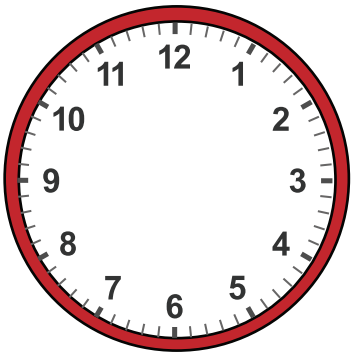

6:30

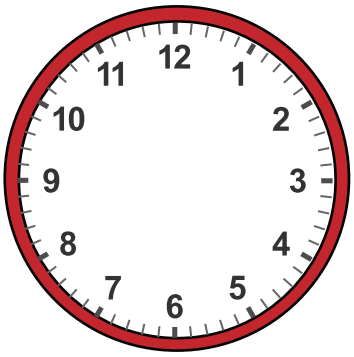

8:30

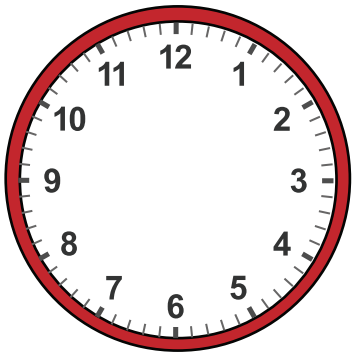

17:30