Date:

Name:

Matching Clock to the Quater Hours Worksheet

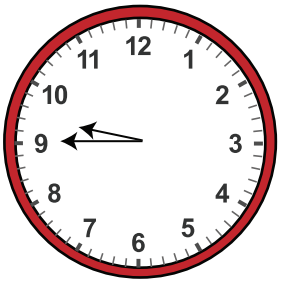

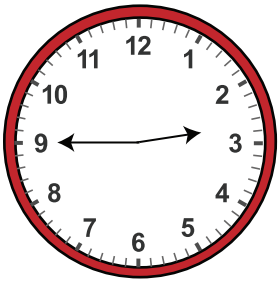

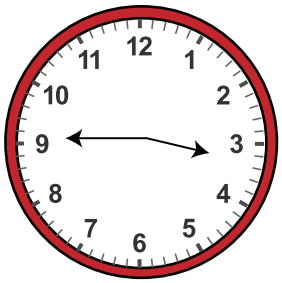

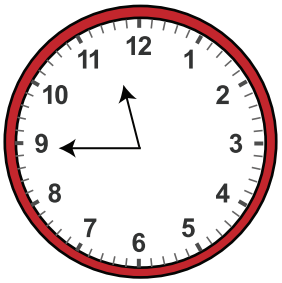

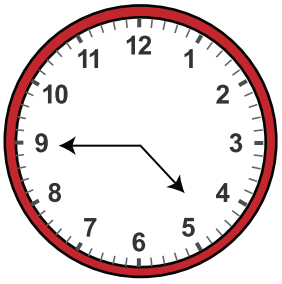

Draw a line to connect matching times

II: 45

3: 45

2: 45

4: 45

9:45

Brainor Free Teaching Worksheets for Kids