Date:

Name:

Matching Clock to the Quater Hours Worksheet

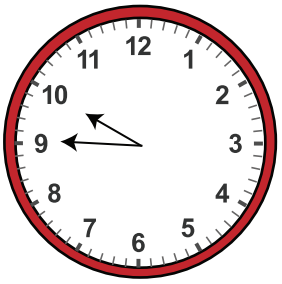

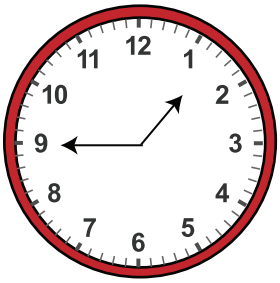

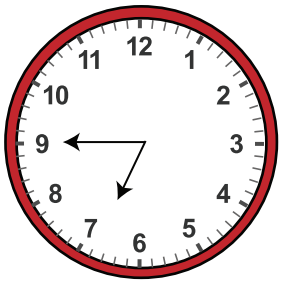

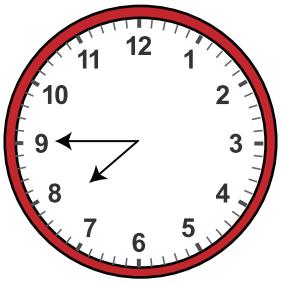

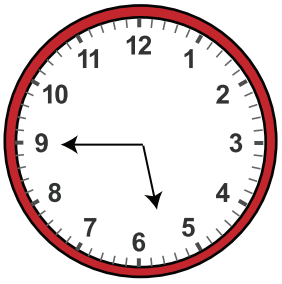

Draw a line to connect matching times

6:45

19:45

9:45

17:45

2:45

Brainor Free Teaching Worksheets for Kids