Date:

Name:

Telling Time to the Quater Hour Cut and Paste Worksheet

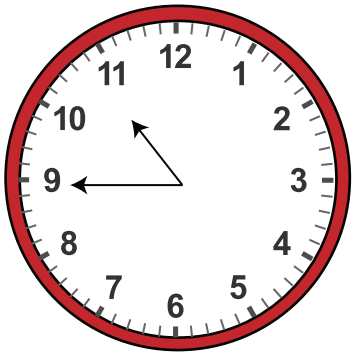

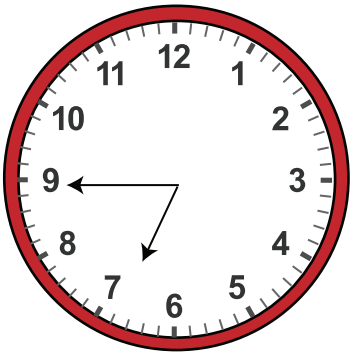

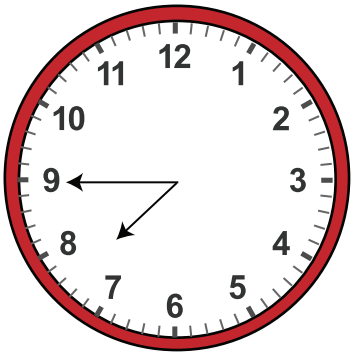

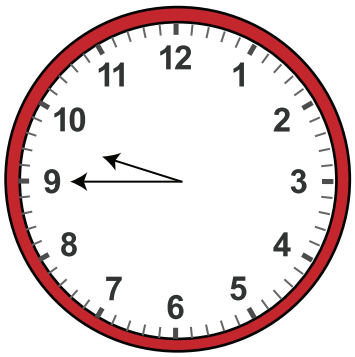

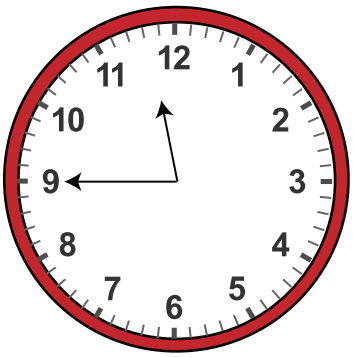

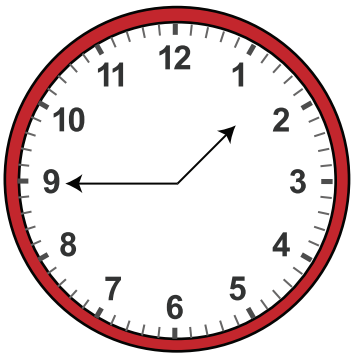

Cut the time and match them to the matching clock

7:45

9:45

11:45

6:45

10:45

13:45