Date:

Name:

Drawing Hands of Clocks to the Quater Hours Worksheet

Draw hands for each clock for the time given below:

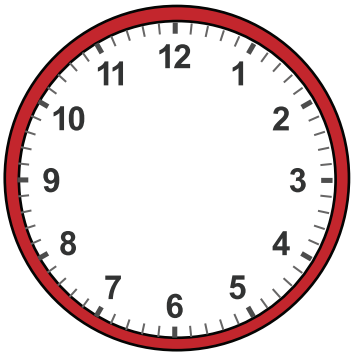

12:45

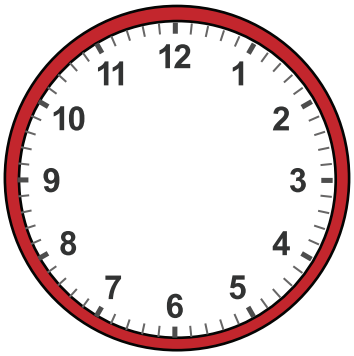

3:45

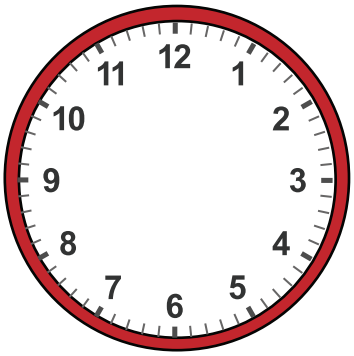

2:45

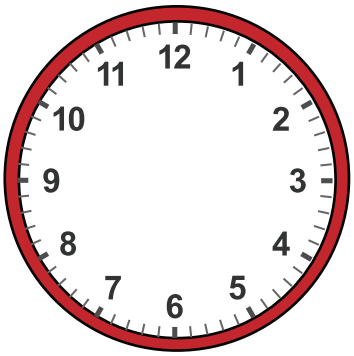

14:45

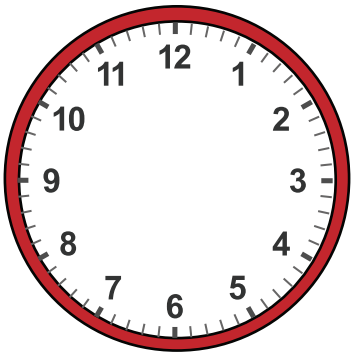

3:45

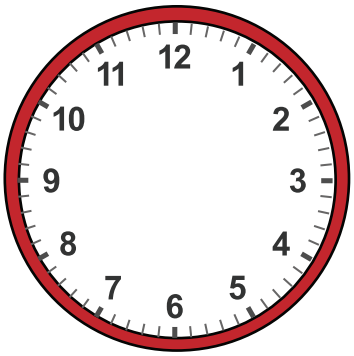

12:45

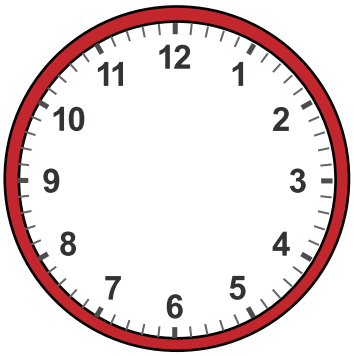

6:45

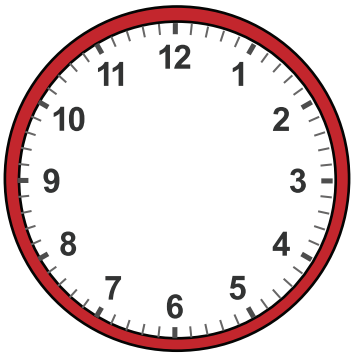

8:45

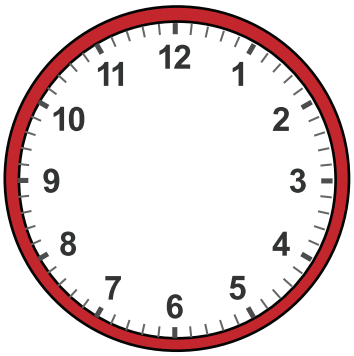

7:45