Name :

Date :

Counting and Finding Missing Numbers Addition Facts to 10

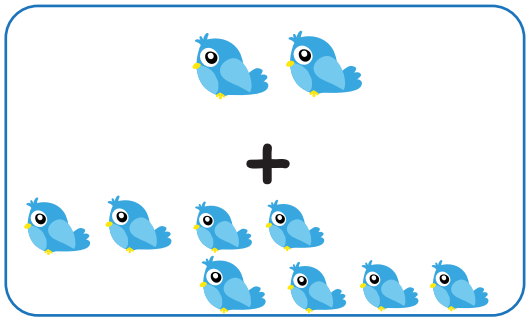

_____ + _____ = 10

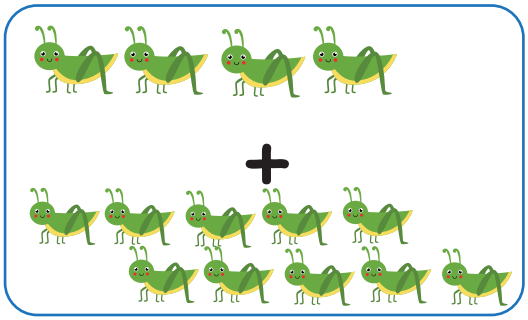

_____ + _____ = 14

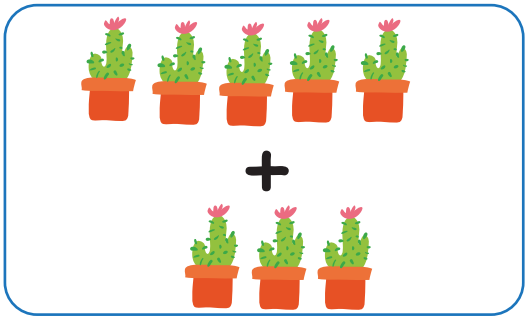

_____ + _____ = 8

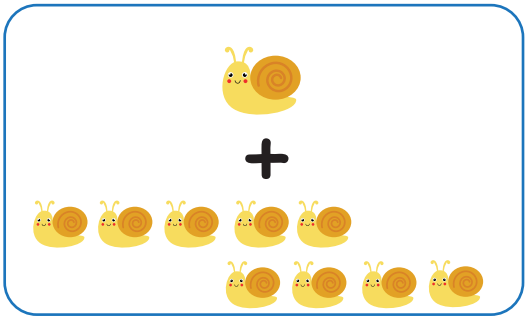

_____ + _____ = 10

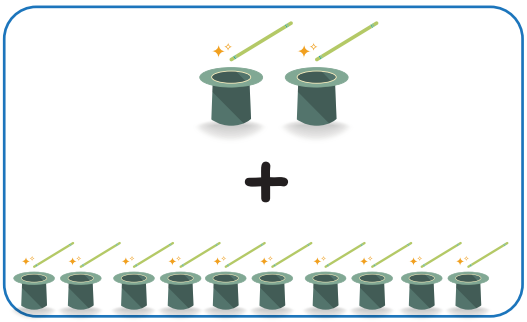

_____ + _____ = 12

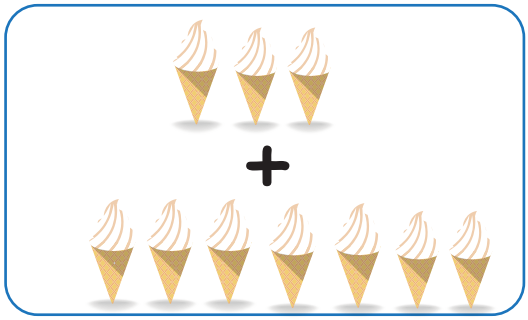

_____ + _____ = 10