Name :

Date :

Counting and Finding Missing Numbers Addition Facts to 10

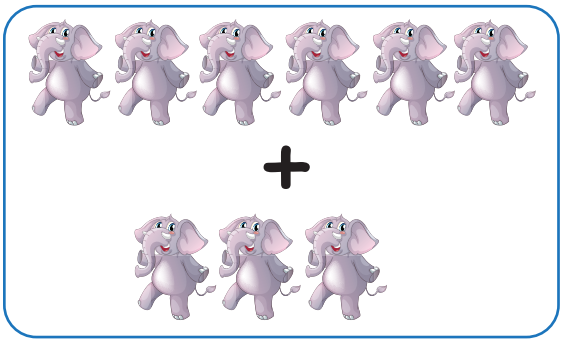

_____ + _____ = 9

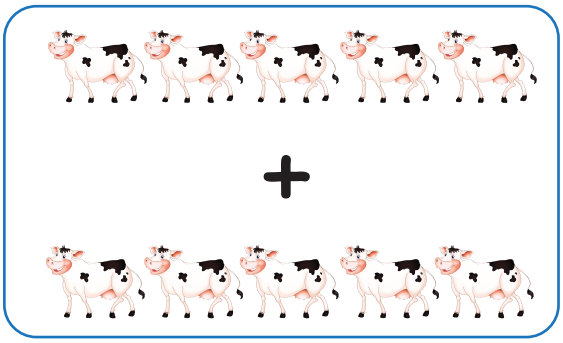

_____ + _____ = 10

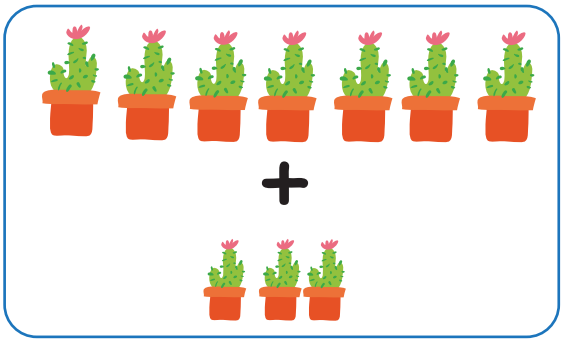

_____ + _____ = 10

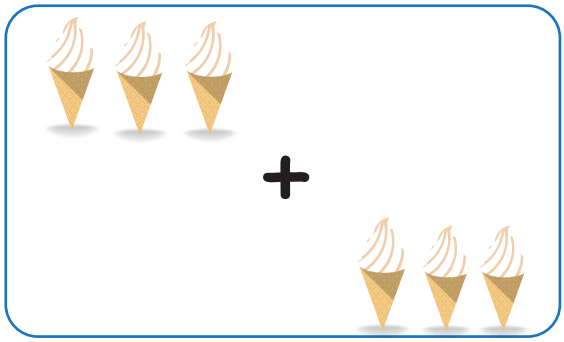

_____ + _____ = 6

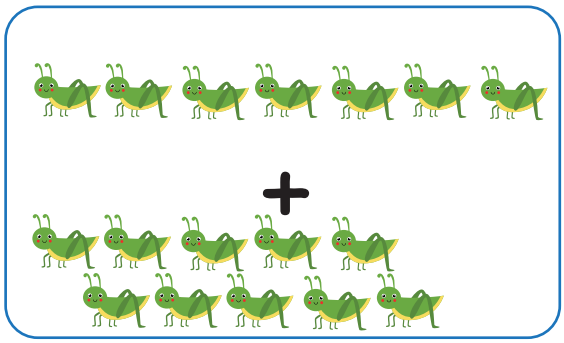

_____ + _____ = 17

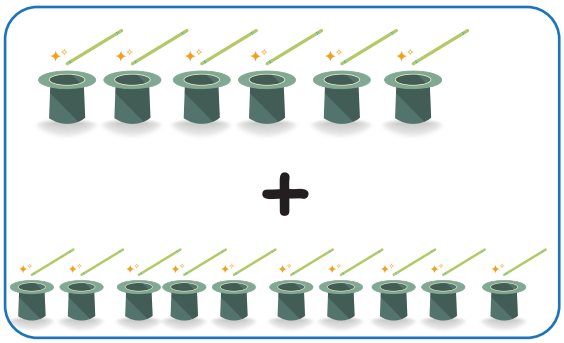

_____ + _____ = 16

Brainor Free Teaching Worksheets for Kids