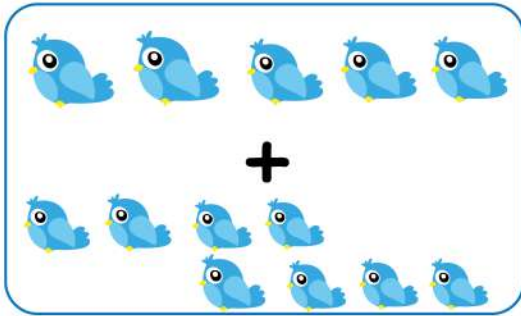


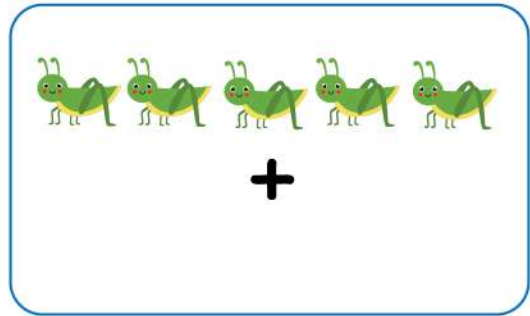
Name :

Date :


Counting and Finding Missing Numbers Addition Facts to 5




_____ + _____ = _____



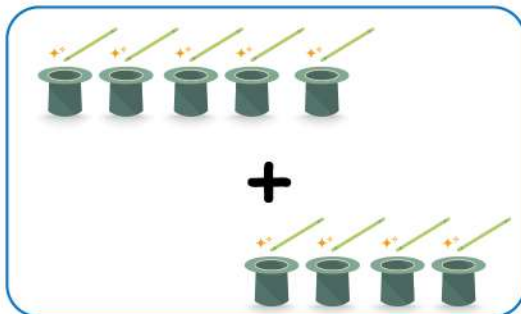
_____ + _____ = _____



_____ + _____ = _____



_____ + _____ = _____



_____ + _____ = _____



_____ + _____ = _____

