Name :

Date :

Double Ten Frame Addition Worksheets

Addition the number with double ten frame.

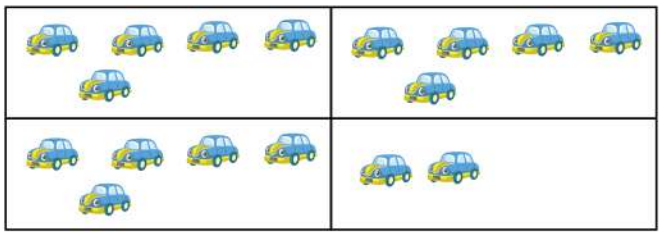

17 + 3 = 20

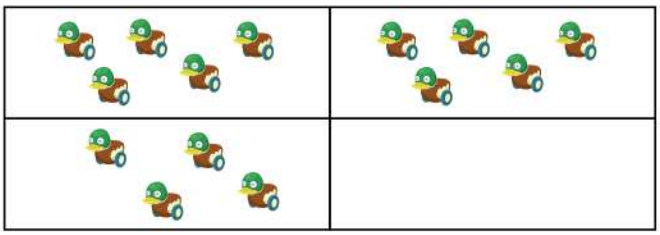

14 + ___ = 16

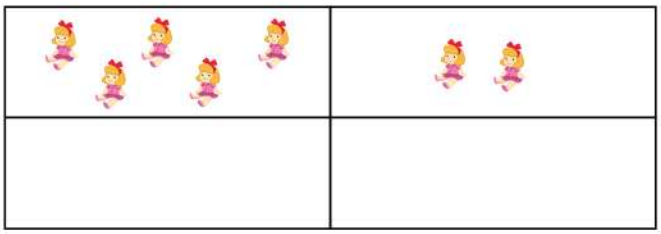

7 + ___ = 11

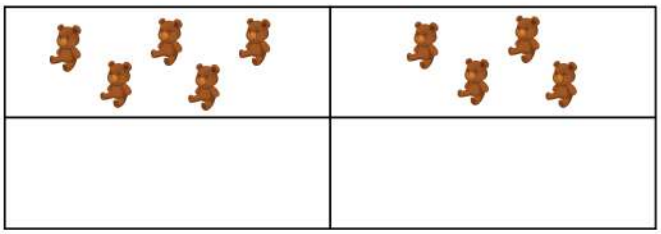

9 + ___ = 17

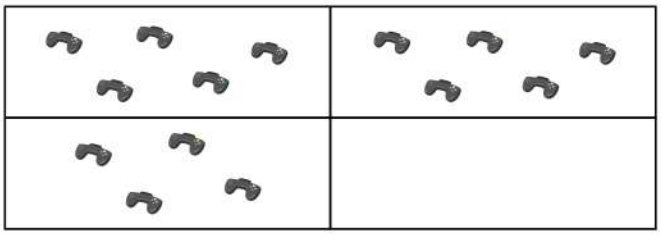

14 + ___ = 19

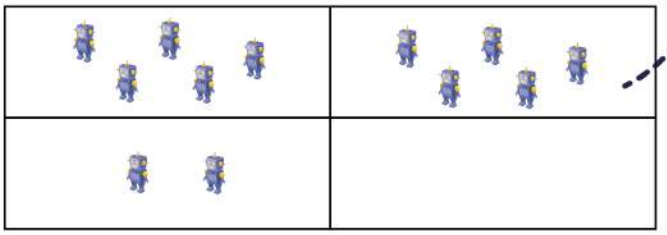

12 + ___ = 15

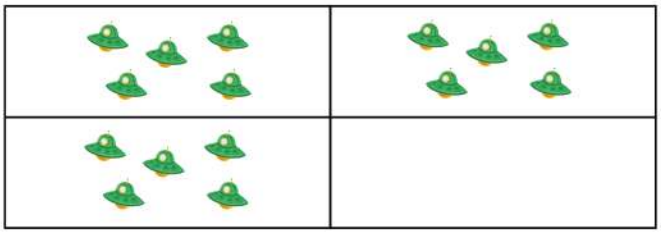

15 + ___ = 21

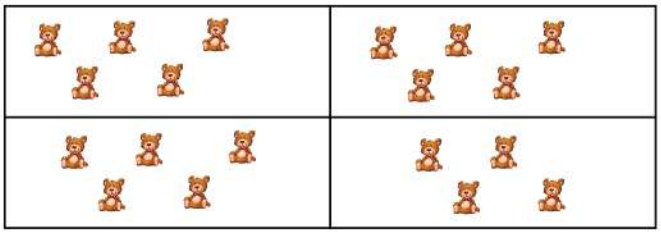

19 + ___ = 24

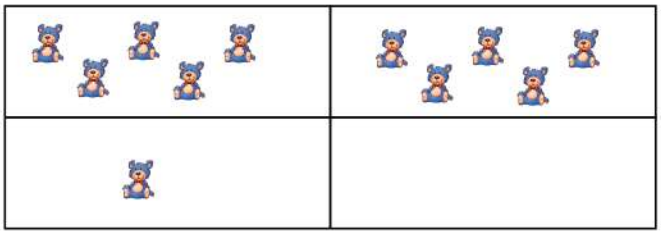

11 + ___ = 18

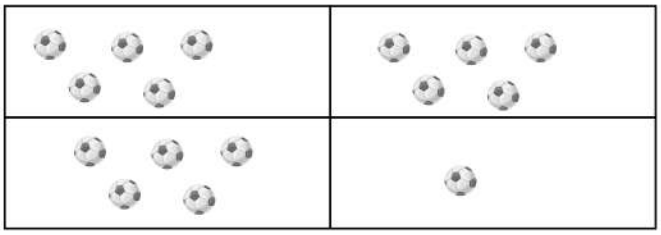

16 + ___ = 22

Brainor Free Teaching Worksheets for Kids