Name :

Date :

Double Ten Frame Addition Worksheets

Addition the number with double ten frame.

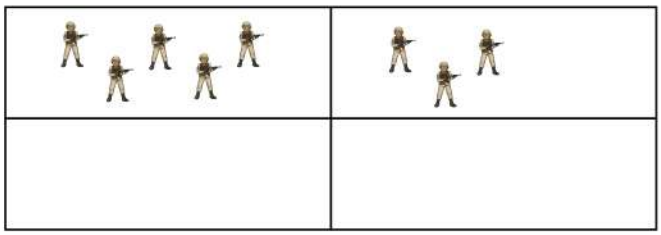

8 + ___ = 12

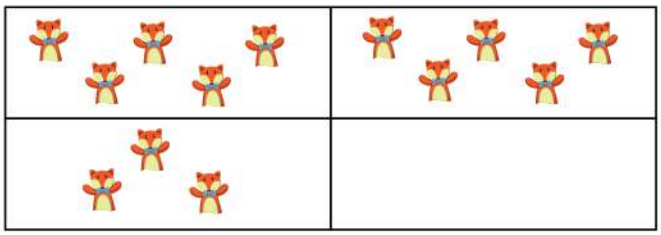

13 + ___ = 18

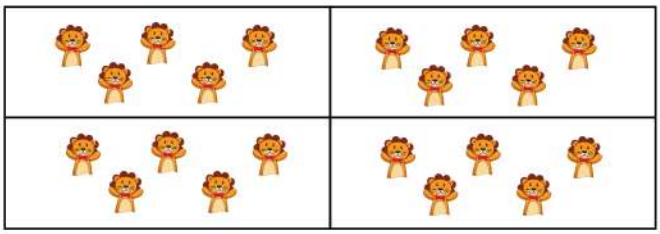

20 + ___ = 25

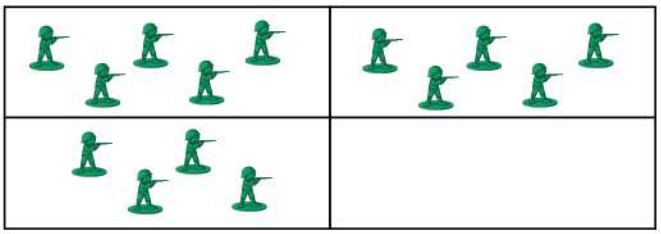

14 + ___ = 30

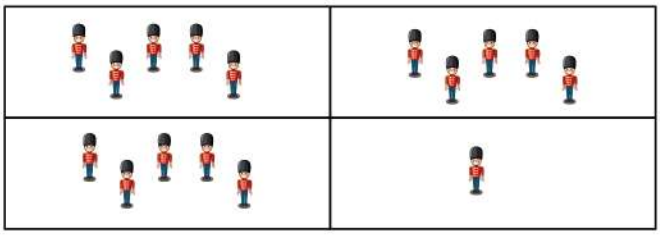

16 + ___ = 26

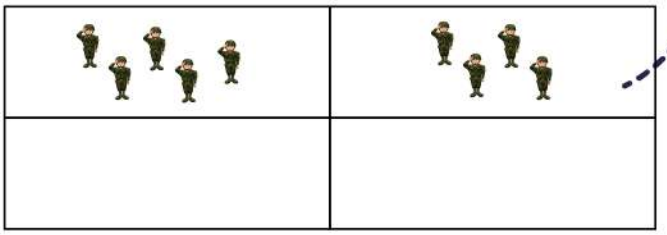

9 + ___ = 19

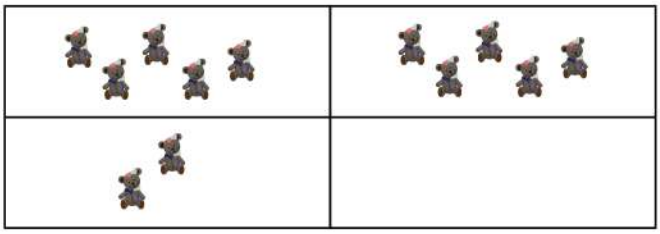

12 + ___ = 28

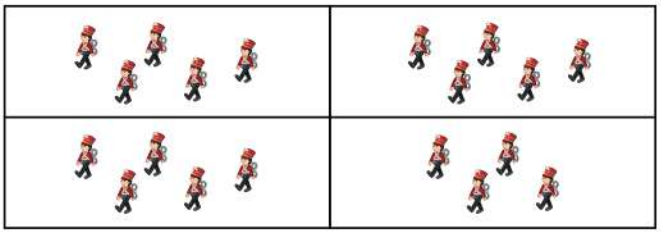

19 + ___ = 23

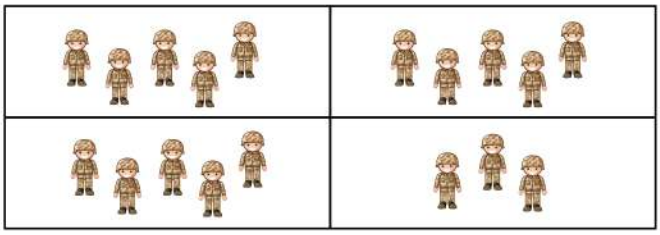

18 + ___ = 27

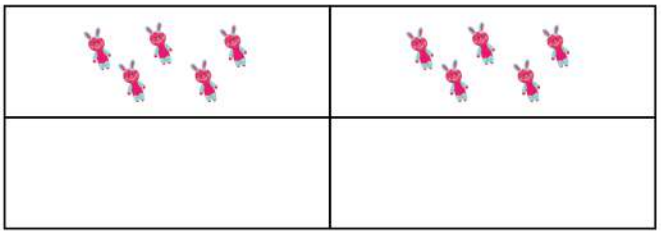

10 + ___ = 13

Brainor Free Teaching Worksheets for Kids