Name :

Date :

Double Ten Frame Addition Worksheets

Addition the number with double ten frame.

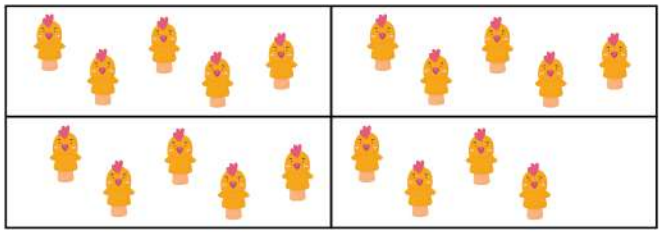

19 + ___ = 32

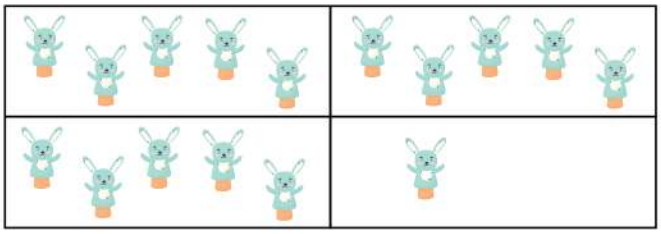

16 + ___ = 27

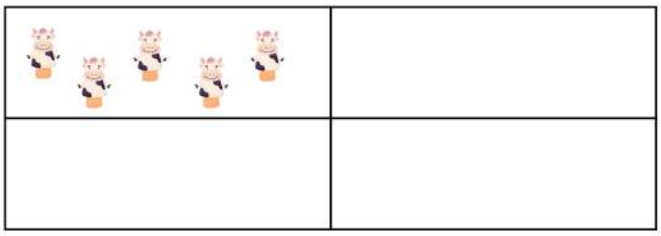

5 + ___ = 15

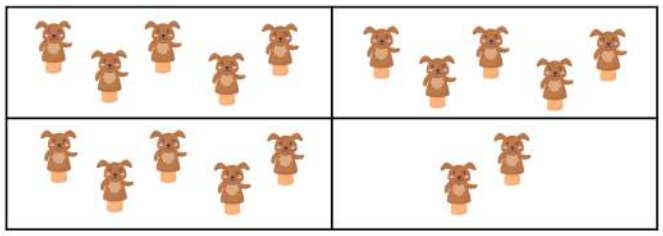

17 + ___ = 32

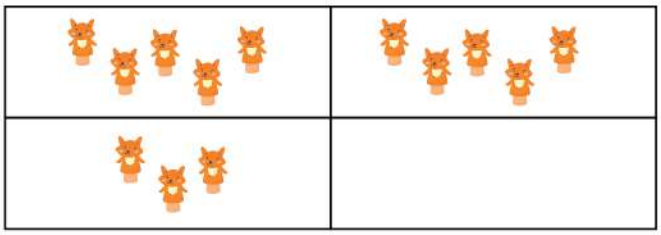

13 + ___ = 29

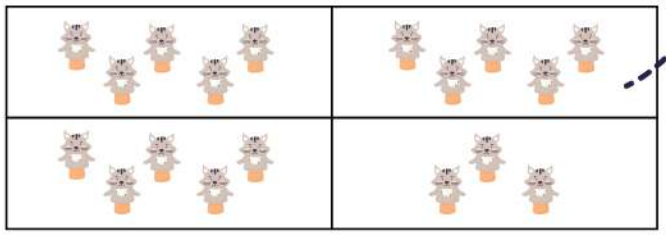

18 + ___ = 33

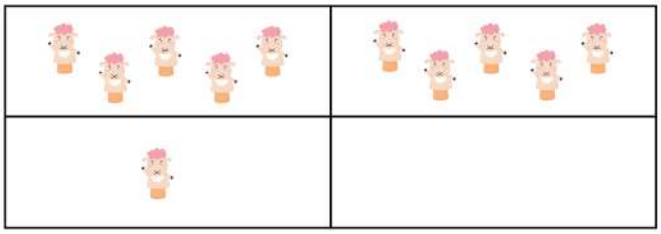

11 + ___ = 24

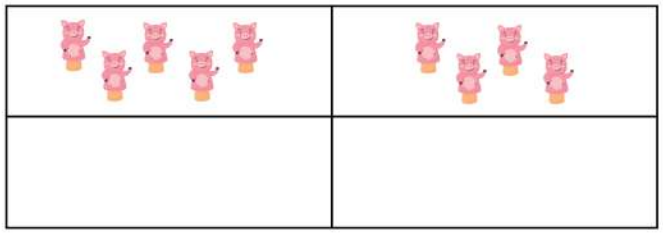

9 + ___ = 19

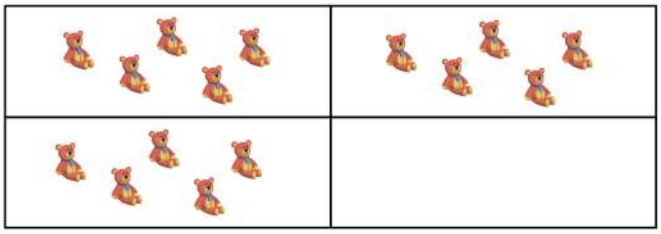

15 + ___ = 21

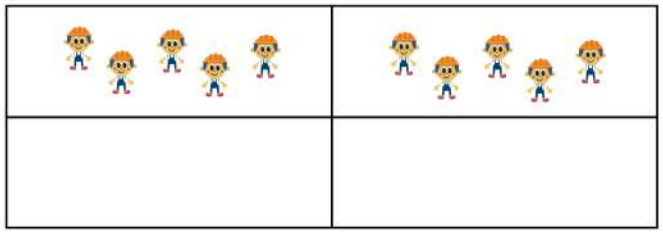

10 + ___ = 37

Brainor Free Teaching Worksheets for Kids