Name :

Date :

Double Ten Frame Addition Worksheets

Comparing between two sets of double ten frame.

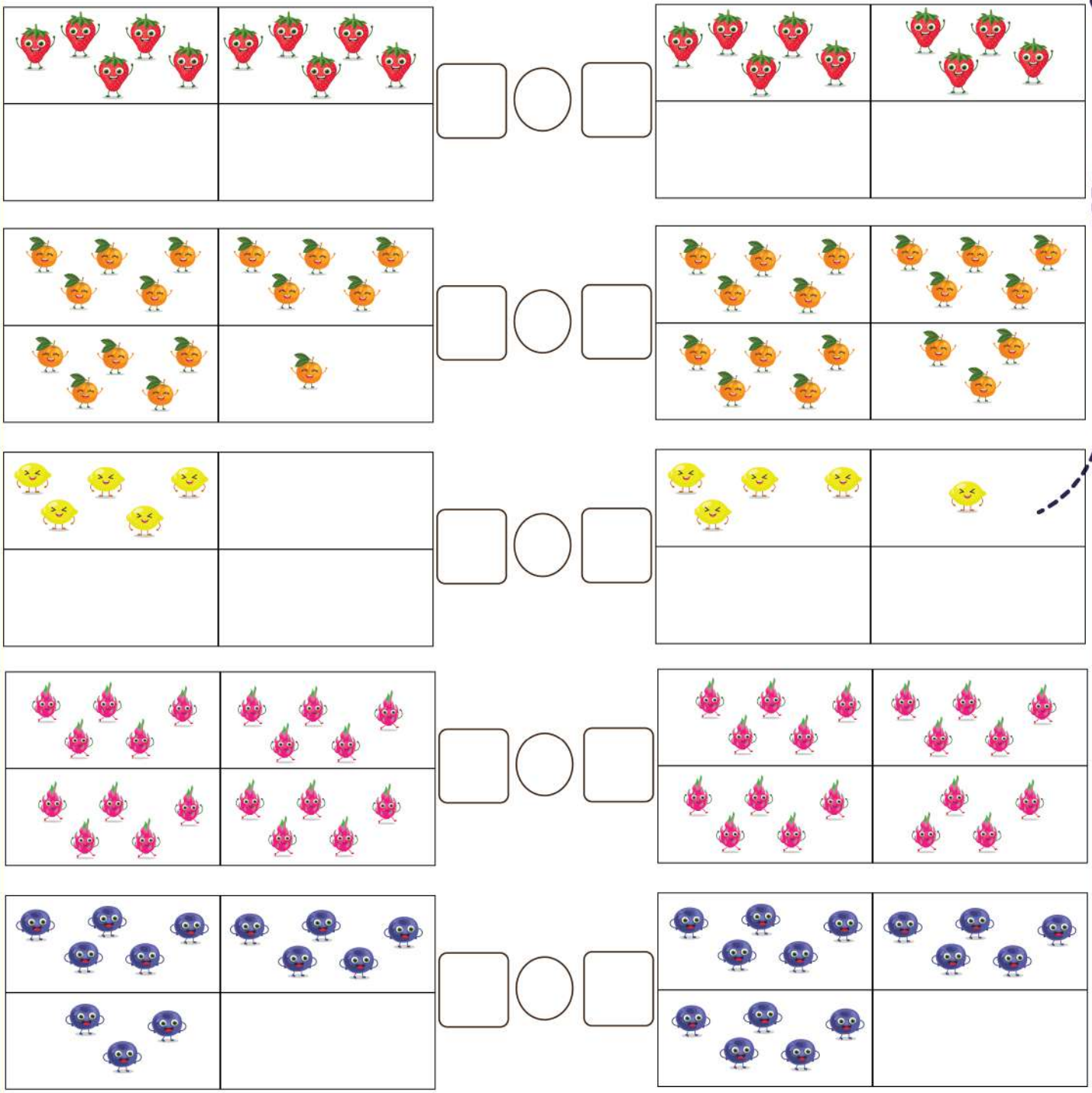

Brainor Free Teaching Worksheets for Kids