Date:

Name:

Worksheet on Finding Elapsed Time to Nearest Hours

Write the time below each clock

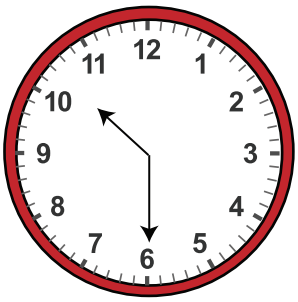
To
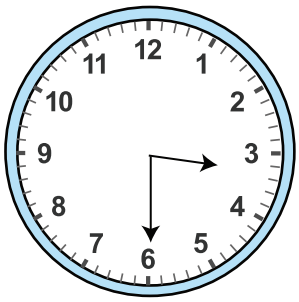

_____ hours

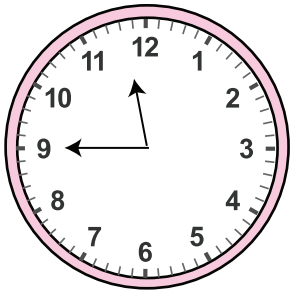
To
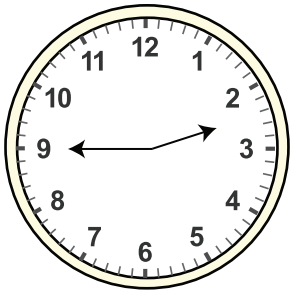

_____ hours

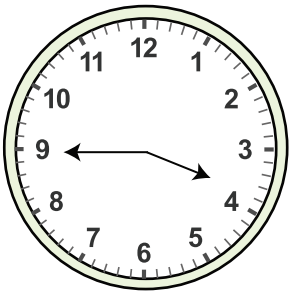
To
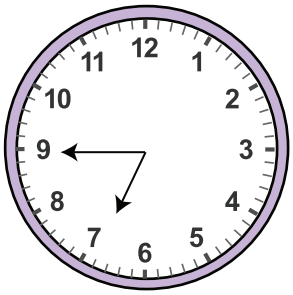

_____ hours

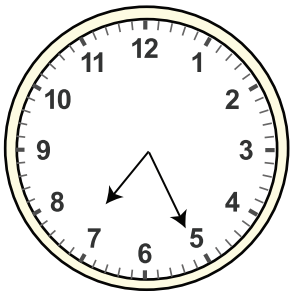
To
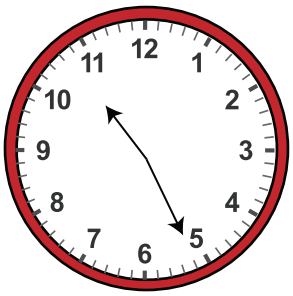

_____ hours

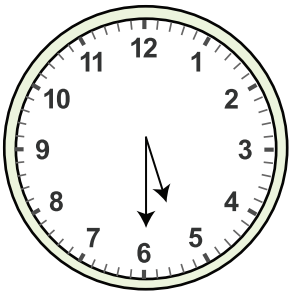
To
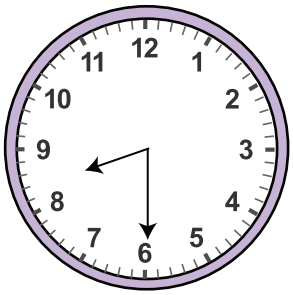

_____ h