Date:

Name:

Cut and Paste Worksheet on Finding Elapsed Time

Cut the time and match them to the matching clock

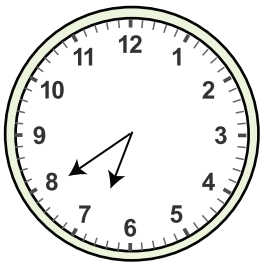
To
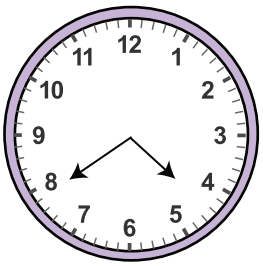

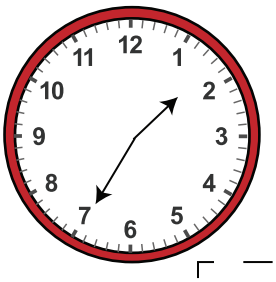
To
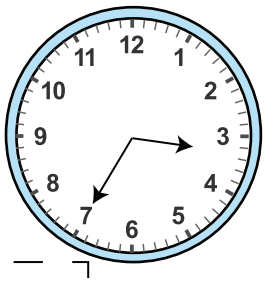

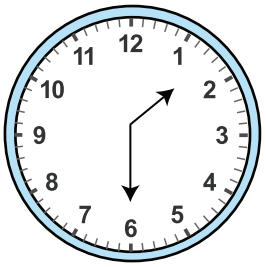
To
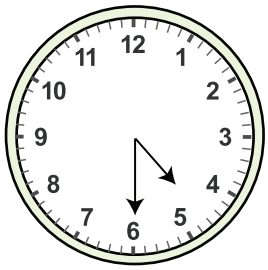

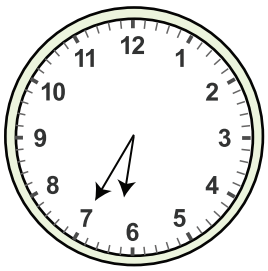
To
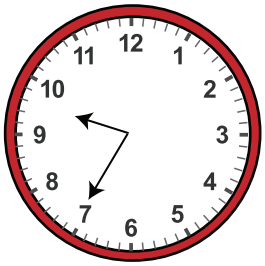

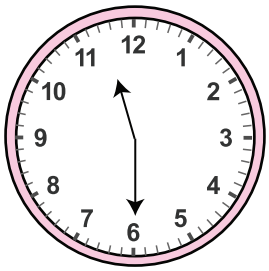
To
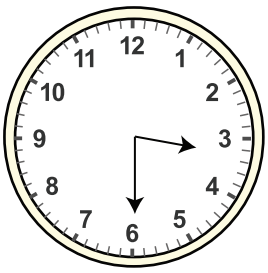

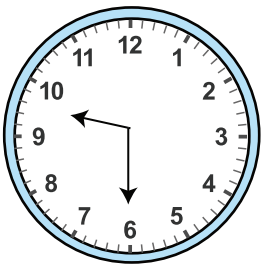
To
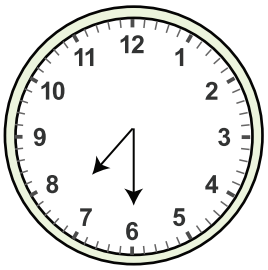

10 hours

3 hours

4 hours

10 hours

3 hours

3 hours