Date:

Name:

Cut and Paste Worksheet on Finding Elapsed Time

Cut the time and match them to the matching clock

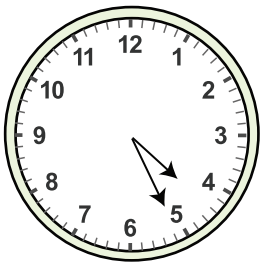
To
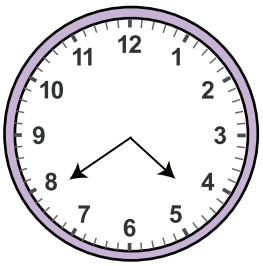

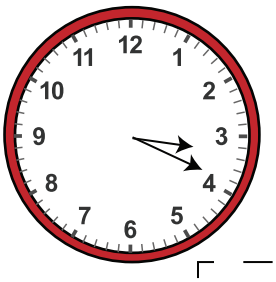
To
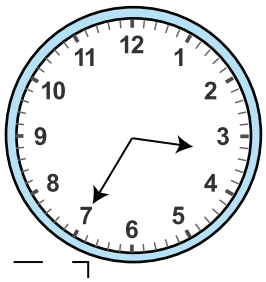

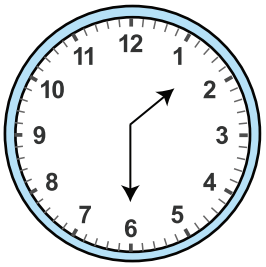
To
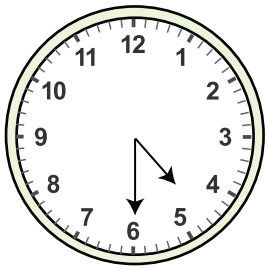

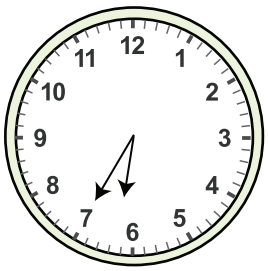
To
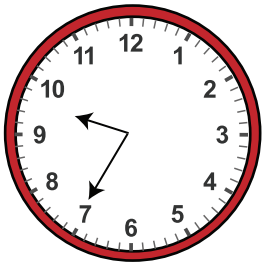

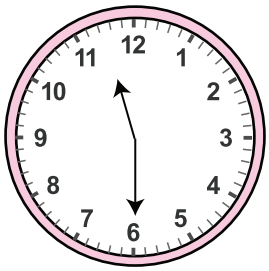
To
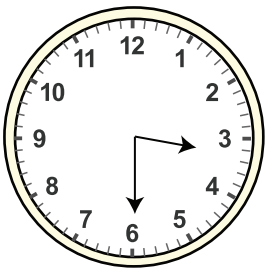

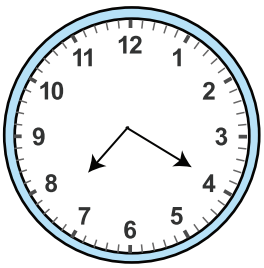
To
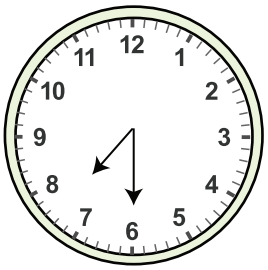

15 minutes

3 hours

10 minutes

15 minutes

3 hours

4 hours