Date:

Name:

Worksheet on Finding Elapsed Time to Nearest Hours and Mintues

Write the time below each clock

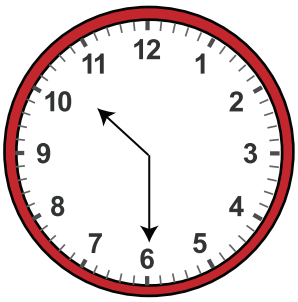
To
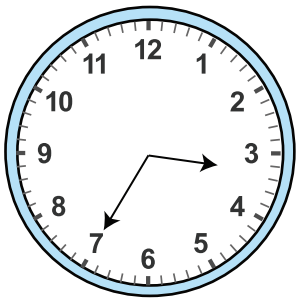

_____ minutes _____ hours

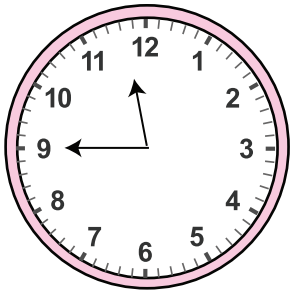
To
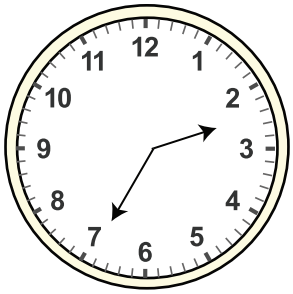

_____ minutes _____ hours

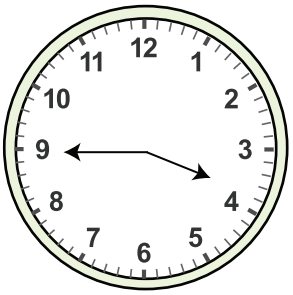
To
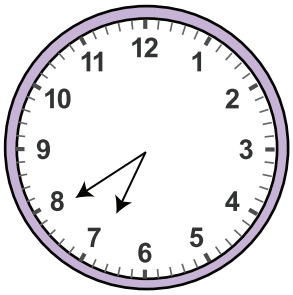

_____ minutes _____ hours

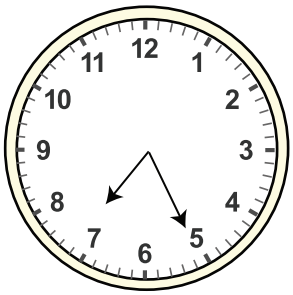
To
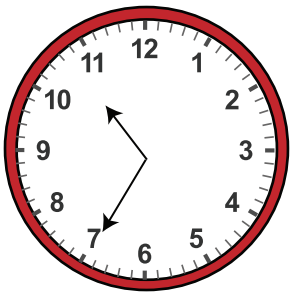

_____ minutes _____ hours

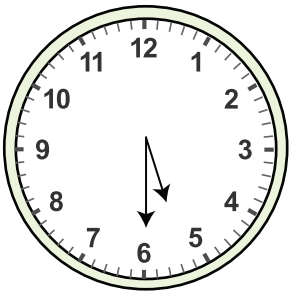
To
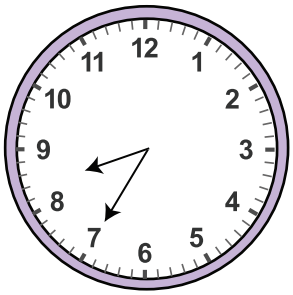

_____ minutes _____ hours