Name:_____

Identify Fractions with Pictures

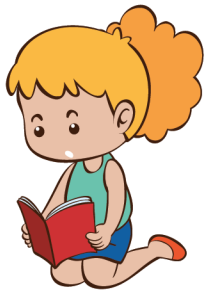

Write the fractions in word form for each shape.

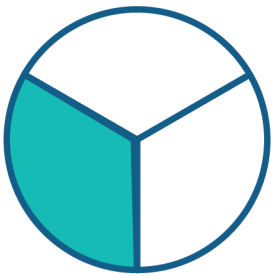

One third

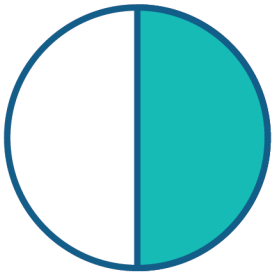

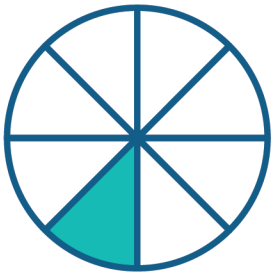

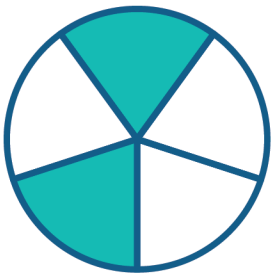

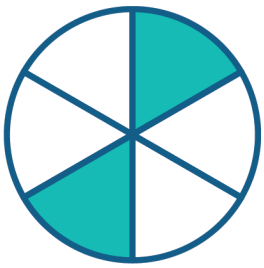

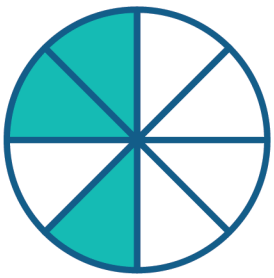

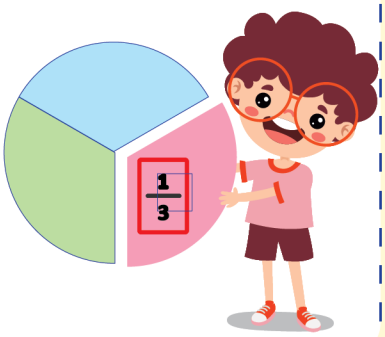

Brainor Free Teaching Worksheets for Kids