Name:_____

Coloring the Parts of a Whole

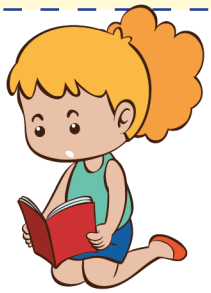

Color the part of the shape mentioned below each shape.

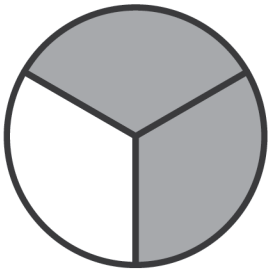

Color two thirds

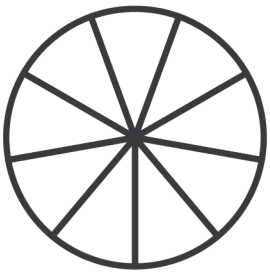

Color four ninths

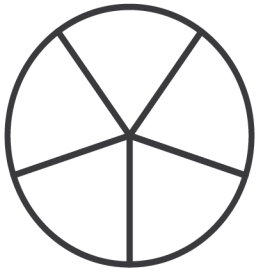

Color two fifths

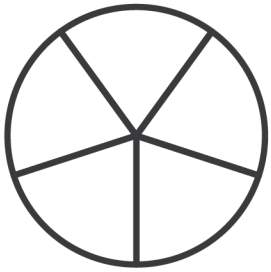

Color three fifths

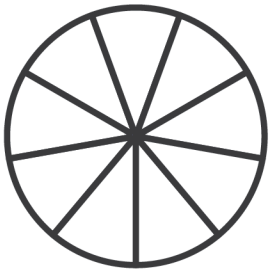

Color seven ninths

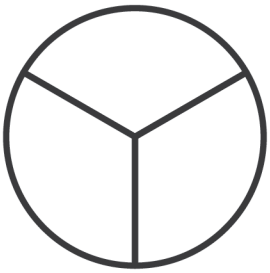

Color one third

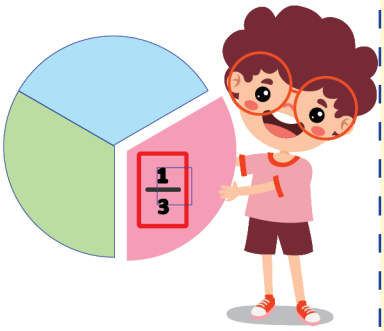

Brainor Free Teaching Worksheets for Kids