Name:_____

Coloring the Parts of a Whole

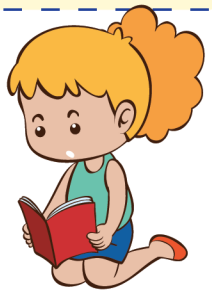

Color the part of the shape mentioned below each shape.

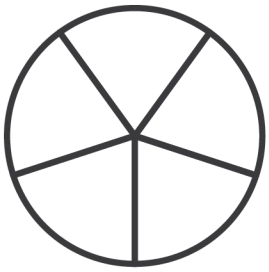

Color one fifth

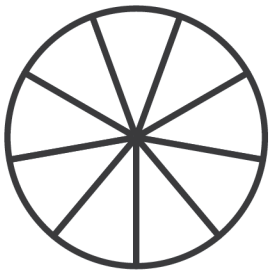

Color two ninths

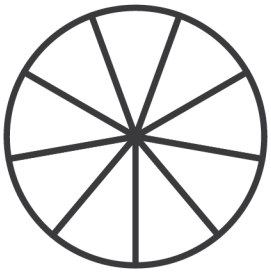

Color five ninths

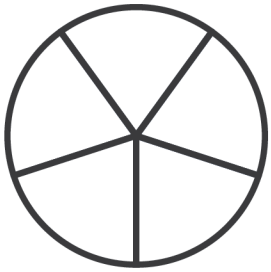

Color five fifths

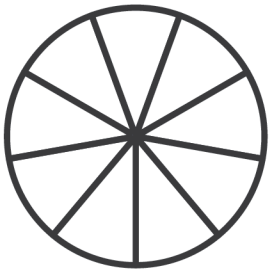

Color six ninths

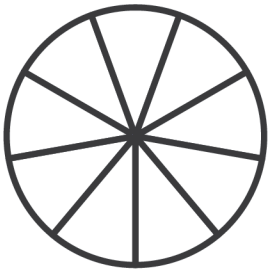

Color eight ninths

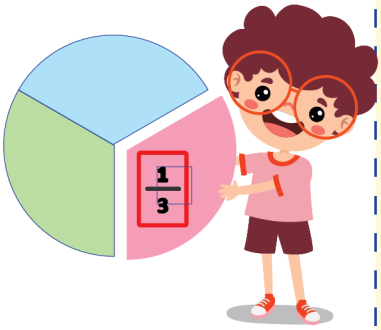

Brainor Free Teaching Worksheets for Kids