Name:_____

# Coloring the Parts of a Whole

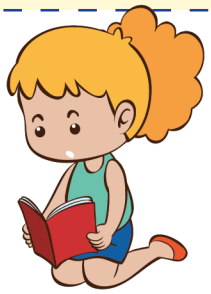

Color the part of the shape mentioned below each shape.

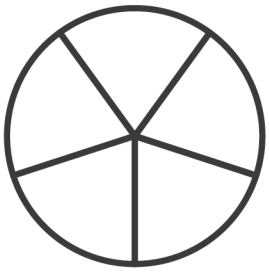

Color four fifths

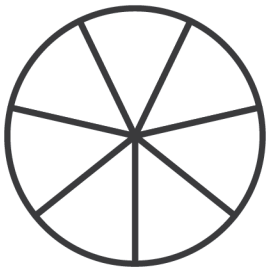

Color five sevenths

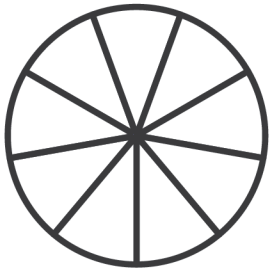

Color seven ninths

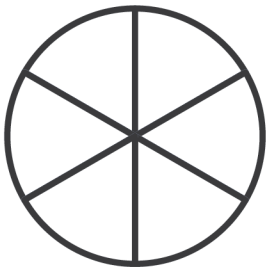

Color three sixths

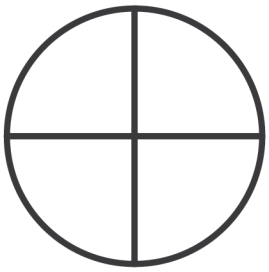

Color two fourths

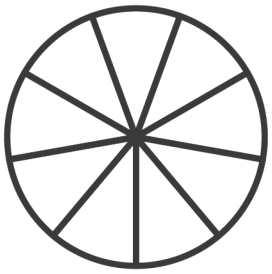

Color four ninths

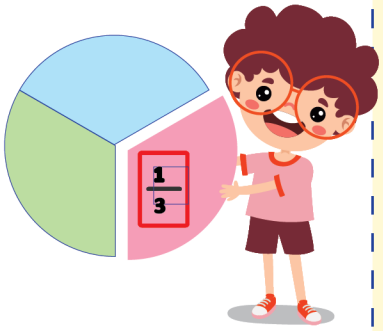


Brainor Free Teaching Worksheets for Kids