Name:_____

Writing Fractions by Circling Pictures

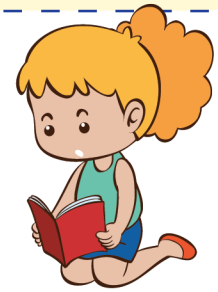

Write the fraction circled for each group

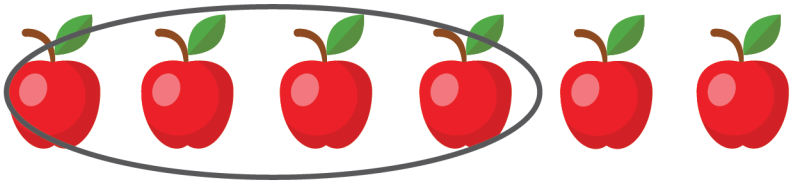

= $\frac{4}{6}$

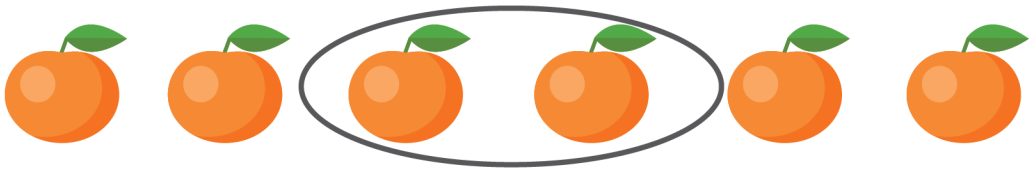

= ☐

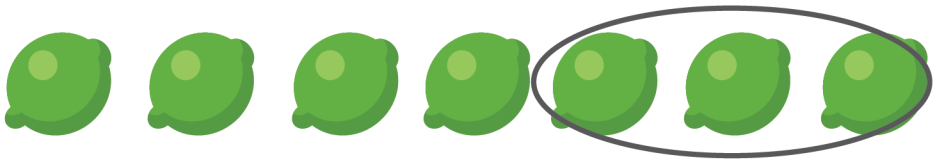

= ☐

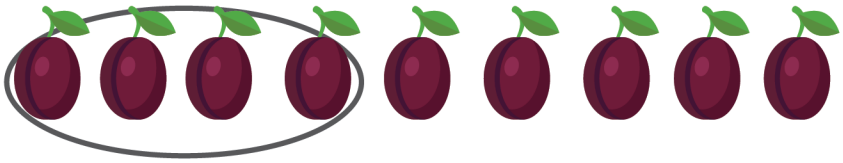

= ☐

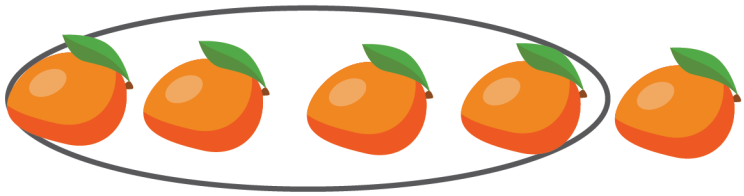

= ☐

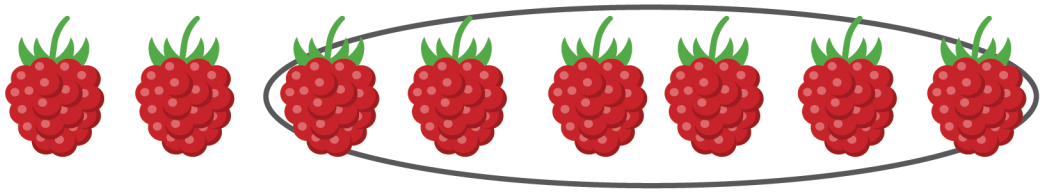

= ☐

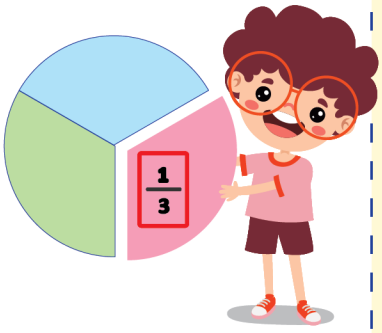

Brainor Free Teaching Worksheets for Kids