Name: _____

Finding Subtraction Facts to 10 by Crossing Out

Write the subtraction to represent each picture model:

1. 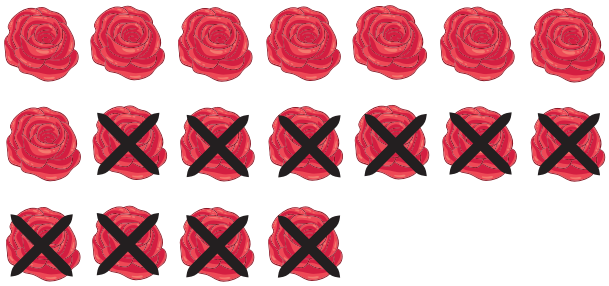

☐ - ☐ = ☐

2. 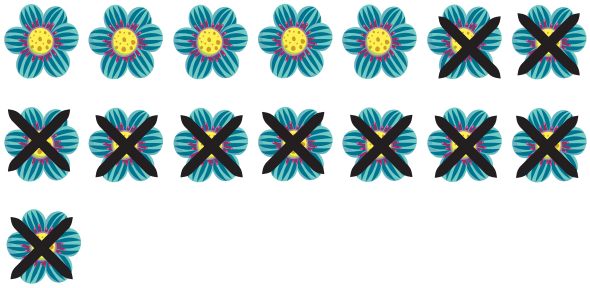

☐ - ☐ = ☐

3. 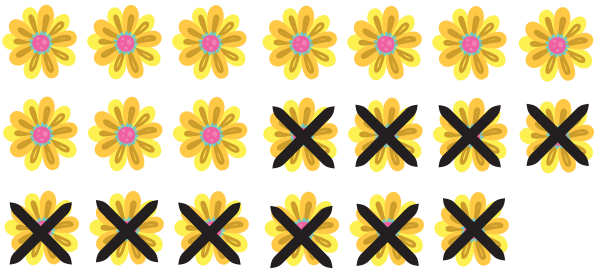

☐ - ☐ = ☐

4. 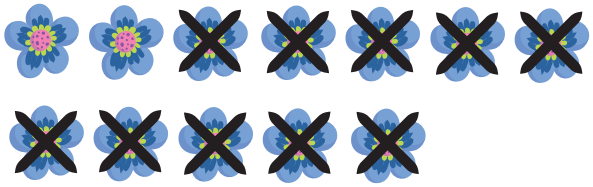

☐ - ☐ = ☐

5. 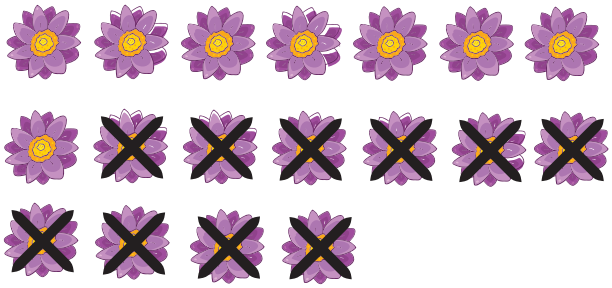

☐ - ☐ = ☐

6. 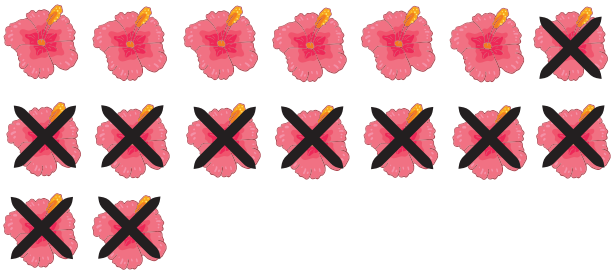

☐ - ☐ = ☐

Brainor Free Teaching Worksheets for Kids