Name: _____

Finding Subtraction Facts to 20 by Crossing Out

Write the subtraction to represent each picture model:

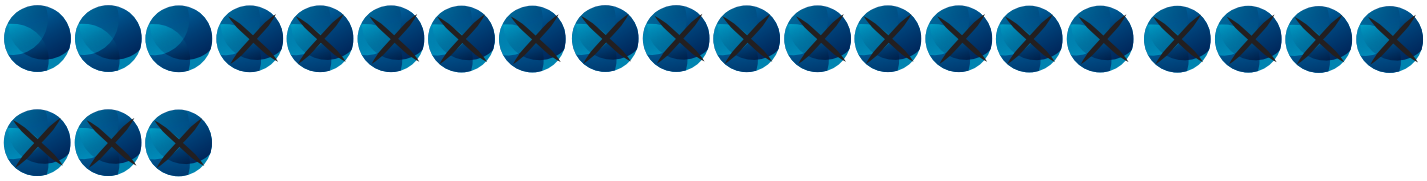

_____ - _____ = _____

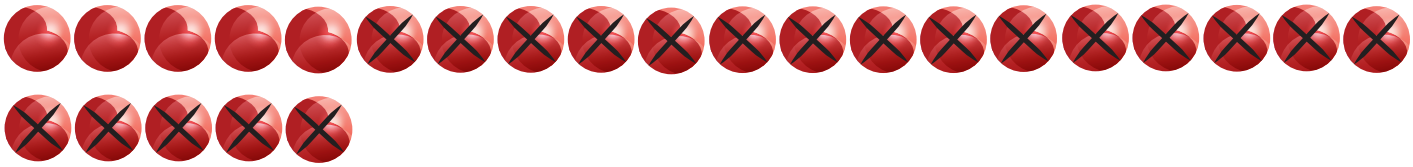

_____ - _____ = _____

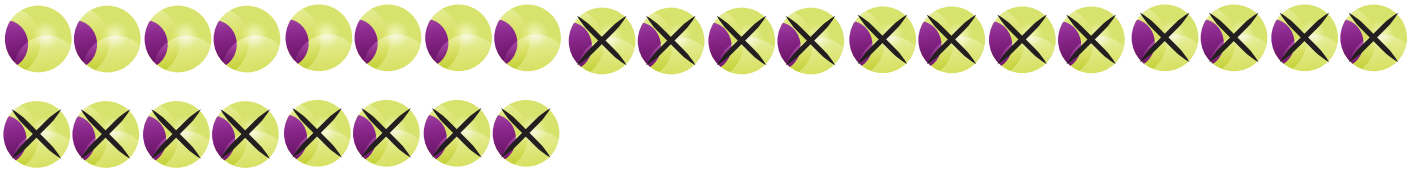

_____ - _____ = _____

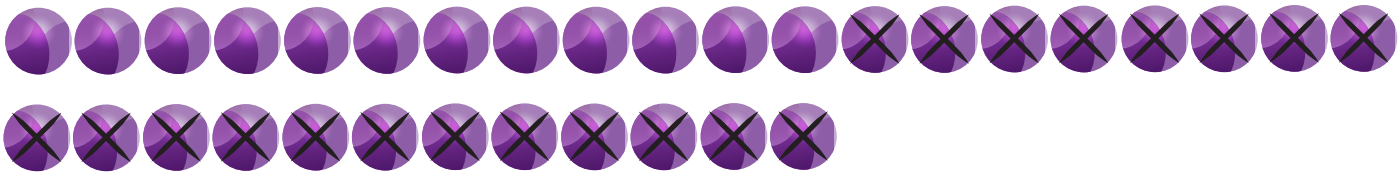

_____ - _____ = _____

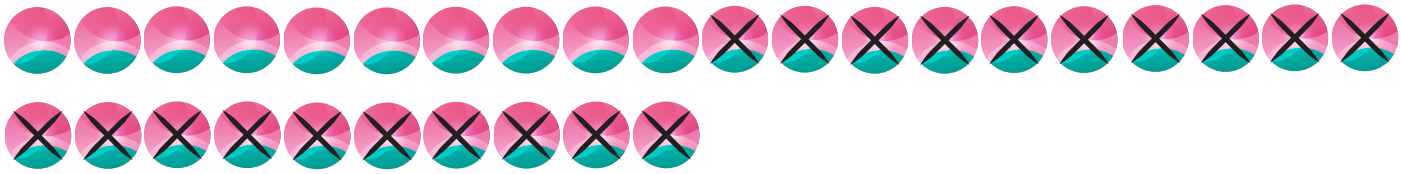

_____ - _____ = _____

Brainor Free Teaching Worksheets for Kids