Name: .....

Labeling 3D Shapes

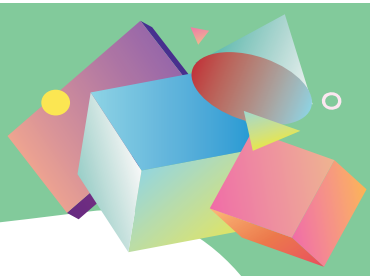

Write down the name of each 3d shape

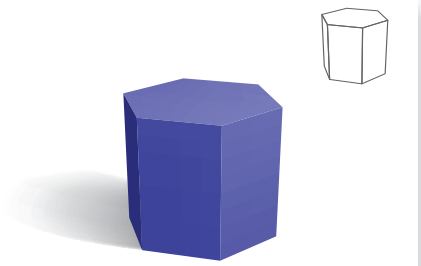

Name: _____

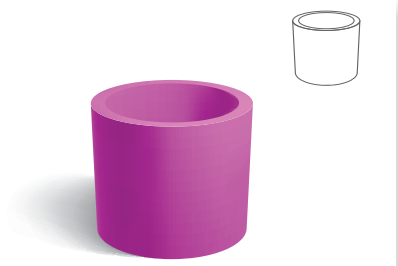

Name: _____

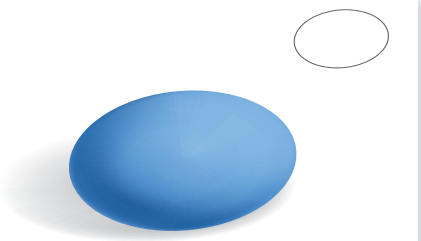

Name: _____

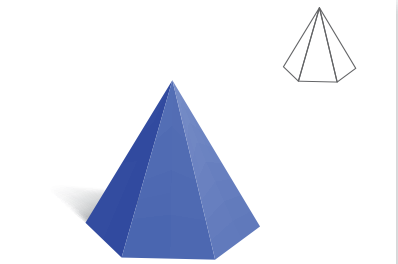

Name: _____

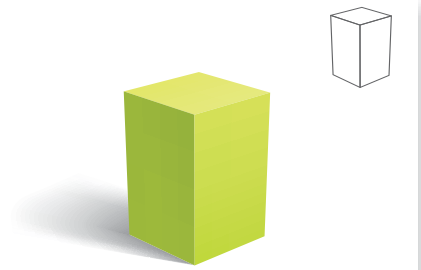

Name: _____

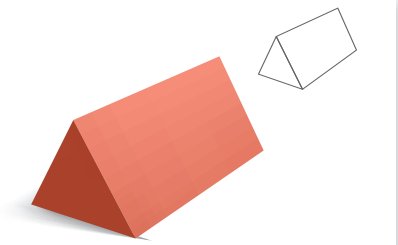

Name: _____

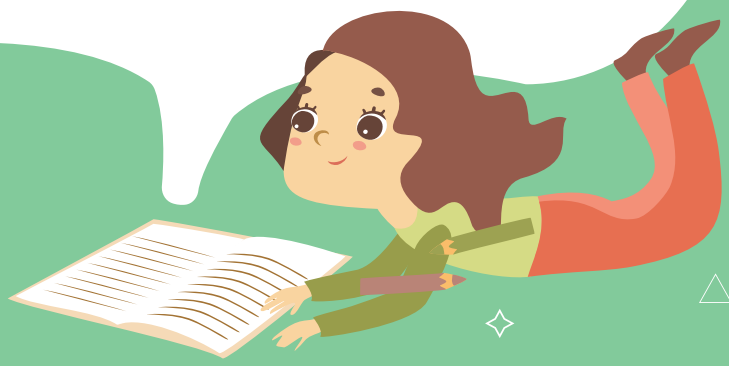

Brainor Free Teaching Worksheets for Kids