Name:_____

Circling Fractions of a Set Worksheets

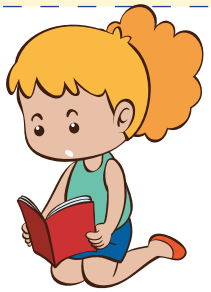

Circle the fractions of each set of objects.

$\frac{2}{3}$	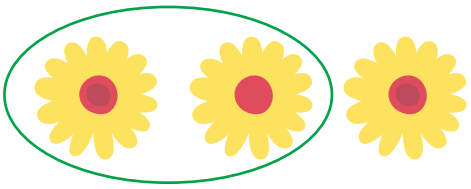
$\frac{4}{5}$	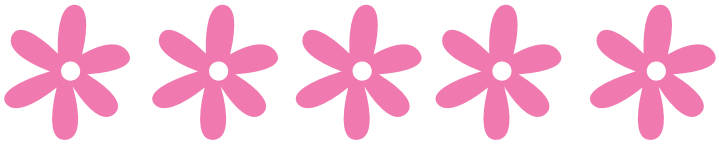
$\frac{1}{4}$	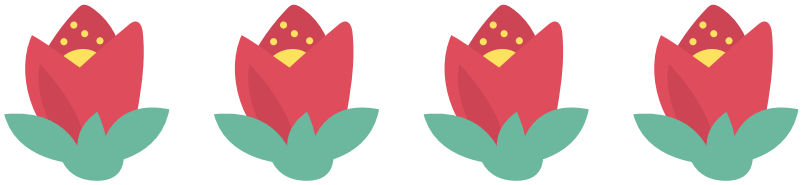
$\frac{6}{7}$	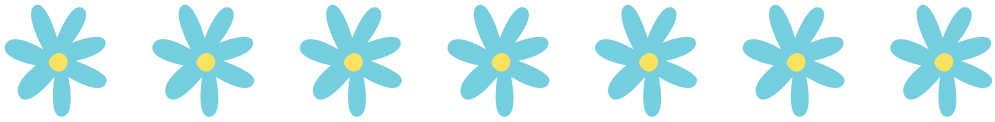
$\frac{8}{10}$	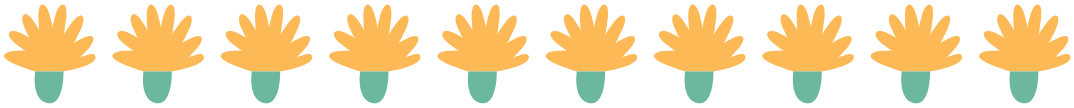
$\frac{5}{6}$	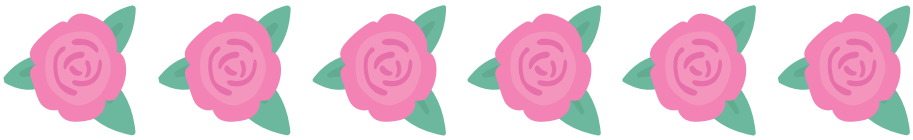

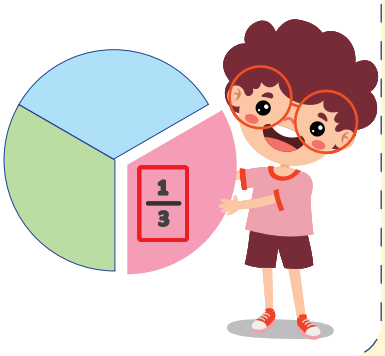

Brainor Free Teaching Worksheets for Kids