Name:_____

Circling Fractions of a Set Worksheets

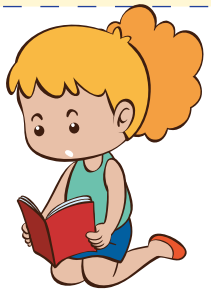

Circle the fractions of each set of objects.

$\frac{2}{6}$	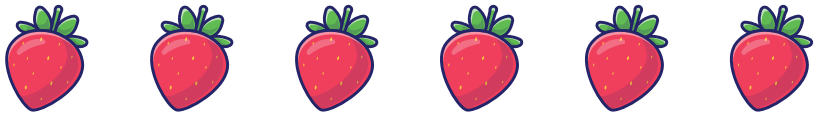
$\frac{3}{4}$	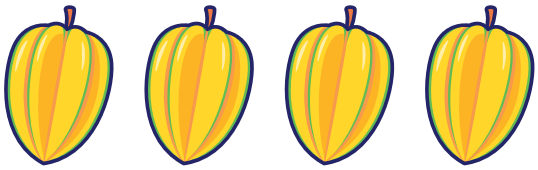
$\frac{3}{7}$	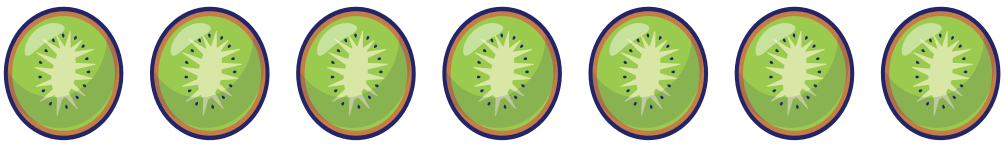
$\frac{4}{9}$	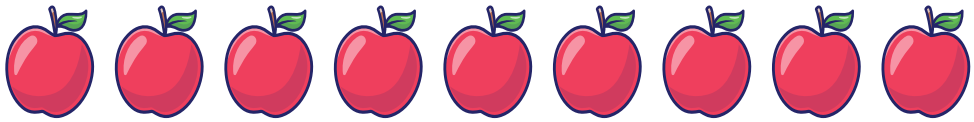
$\frac{3}{5}$	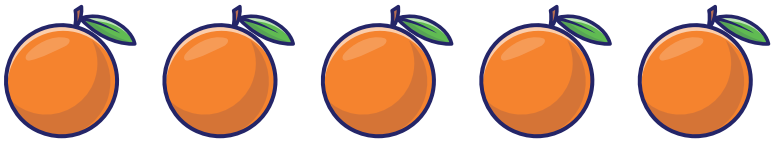
$\frac{2}{3}$	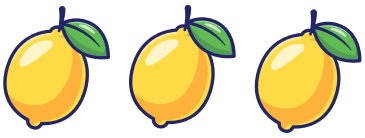

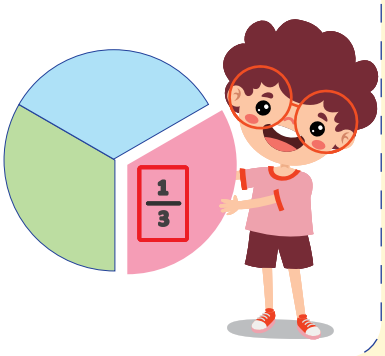

Brainor Free Teaching Worksheets for Kids