Name: _____

Subtraction with Pictures within 10

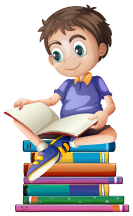

Subtraction

Write the answer inside the box

1 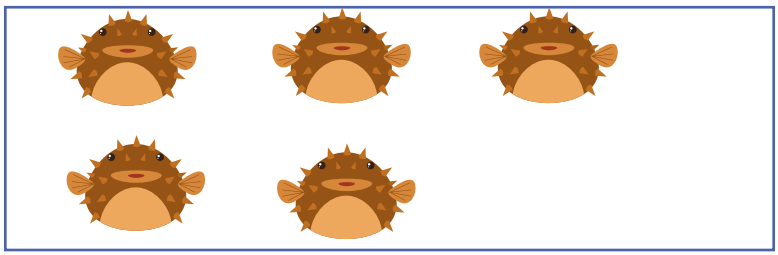

5-1= ☐

2 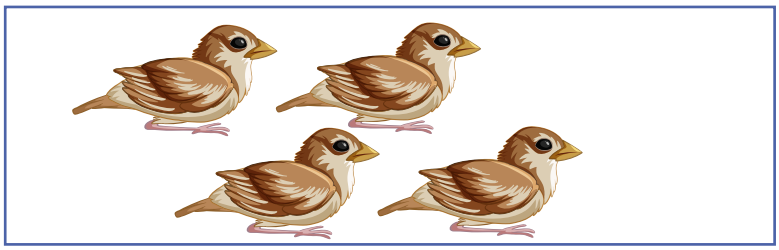

4-3= ☐

3 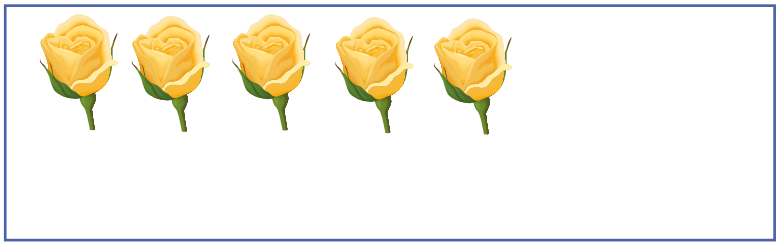

5-2= ☐

4 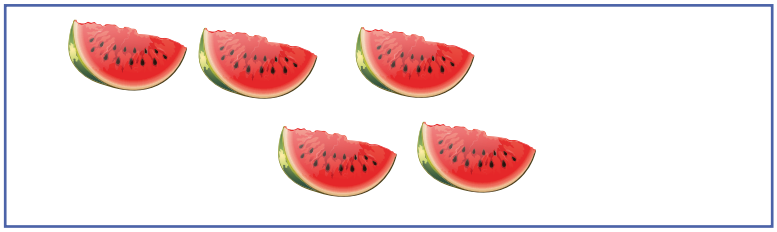

5-3= ☐

5 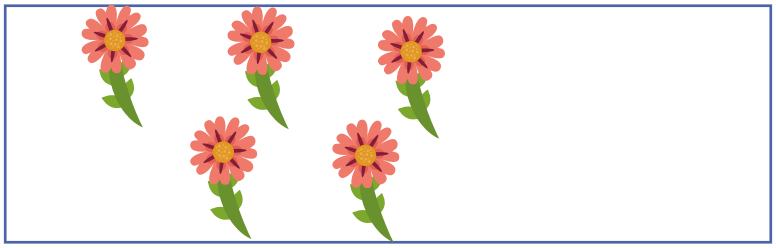

6-5= ☐

Brainor Free Teaching Worksheets for Kids