Name: _____

Subtraction with Pictures within 10

Subtraction

Write the answer inside the box

1 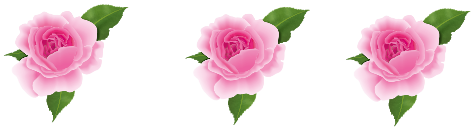 3-0= ☐

2 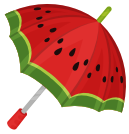 1-1= ☐

3 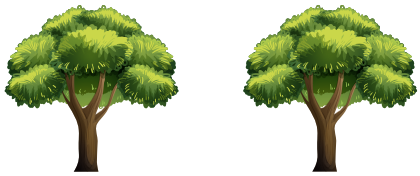 2-0= ☐

4 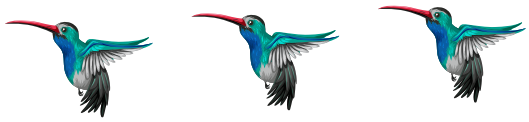 3-3= ☐

5 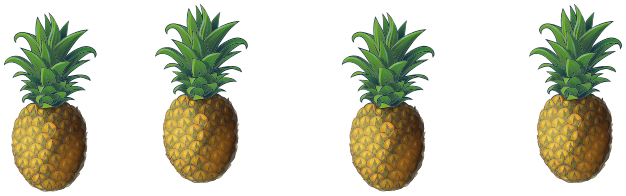 4-1= ☐

Brainor Free Teaching Worksheets for Kids