Name: _____

Worksheet on Subtraction Sentence Making within 10

Circle two numbers that need to be substracted in each set and write down the sentence correctly.

1) 5 3 2

5-3=2

2) 3 1 2

3) 5 1 4

4) 2 1 1

5) 4 2 2

6) 5 4 1

7) 4 1 3

8) 4 3 1

Brainor Free Teaching Worksheets for Kids