Name: _____

# Worksheet on Subtraction Sentence Making within 10

Circle two numbers that need to be substracted in each set and write down the sentence correctly.

1)

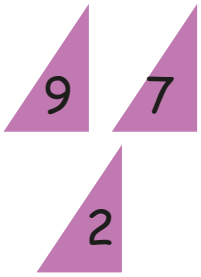


2)

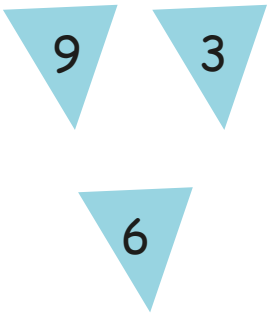


3)

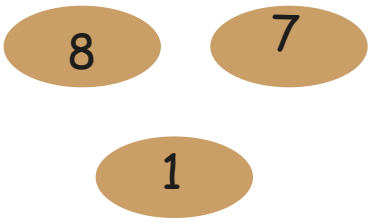


4)

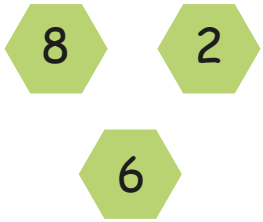


5)

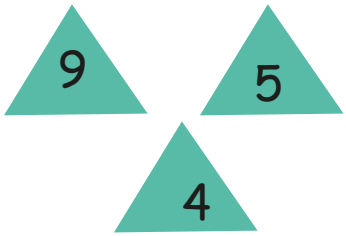


6)

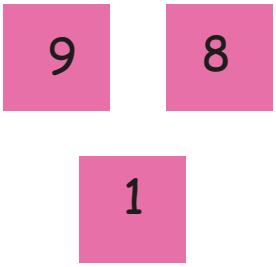


7)

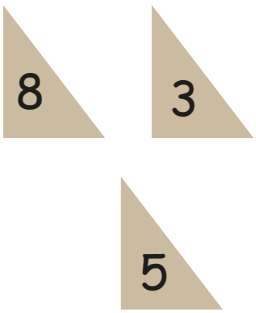


8)

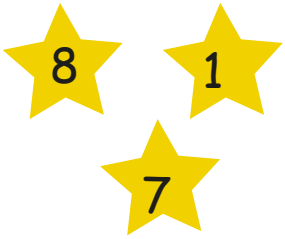


Brainor Free Teaching Worksheets for Kids