Name :

Date :

How Many Tens and Ones Worksheet

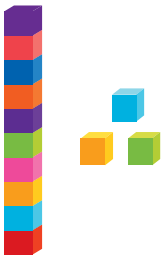

Counting tens and ones using blocks.

Tens → 1

Ones → 3

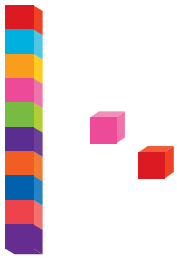

Tens →

Ones →

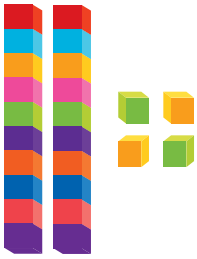

Tens →

Ones →

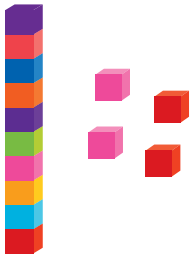

Tens →

Ones →

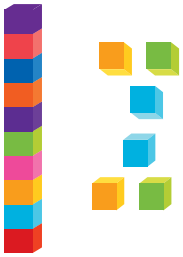

Tens →

Ones →

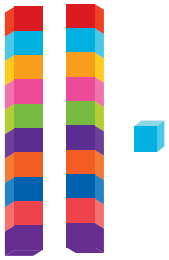

Tens →

Ones →

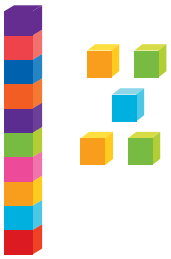

Tens →

Ones →

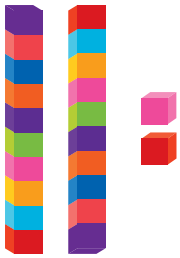

Tens →

Ones →

Brainor Free Teaching Worksheets for Kids