Name :

Date :

How Many Tens and Ones Worksheet

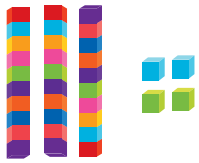

Counting tens and ones using blocks.

Tens→

Ones→

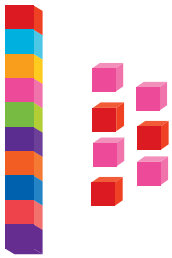

Tens→

Ones→

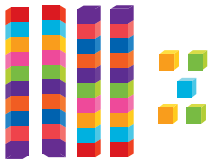

Tens→

Ones→

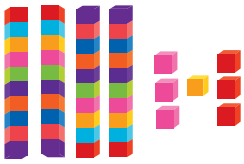

Tens→

Ones→

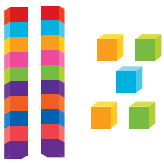

Tens→

Ones→

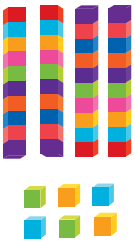

Tens→

Ones→

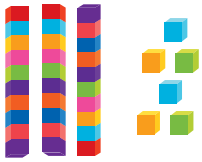

Tens→

Ones→

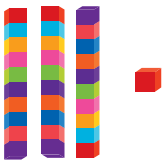

Tens→

Ones→