Name: _____

Worksheet on Subtraction from 20 Using Objects

Find the differences from using hand gestures:

1. 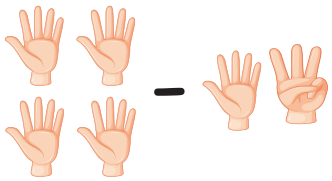 = 12

2. 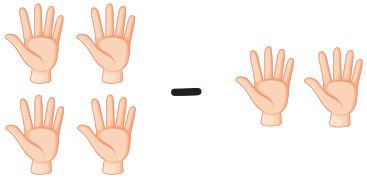 =

3. 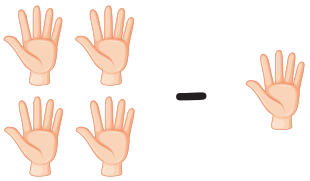 =

4. 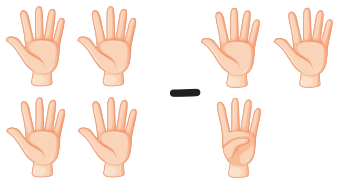 =

5. 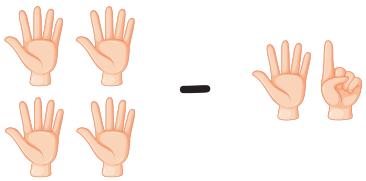 =

6. 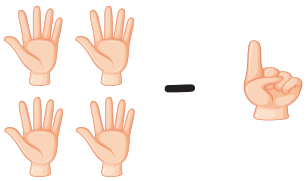 =

7. 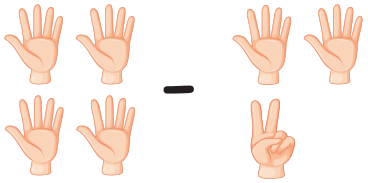 =

8. 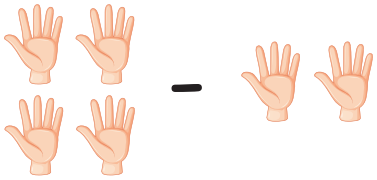 =

9. 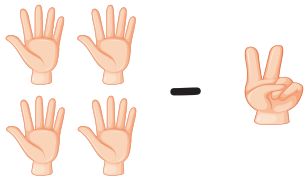 =

10. 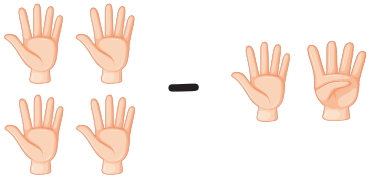 =

Brainor Free Teaching Worksheets for Kids