Counting Dice for Addition to 10

Count the dots on dice, add them and write the results in the right box.

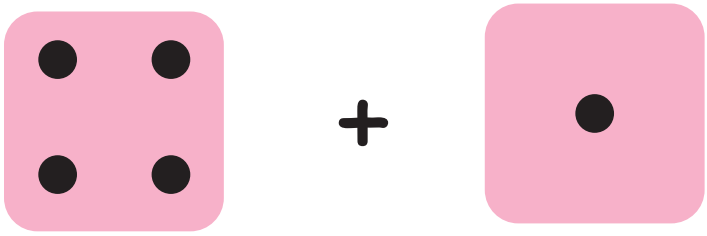

5

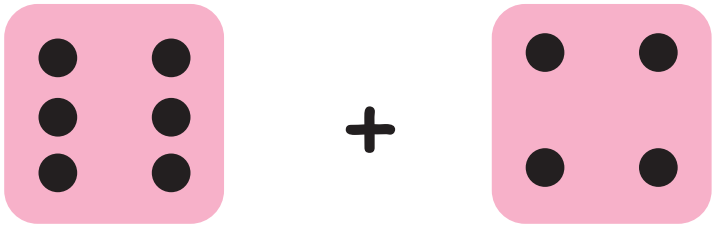

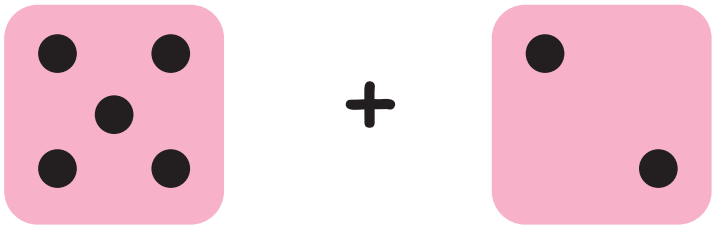

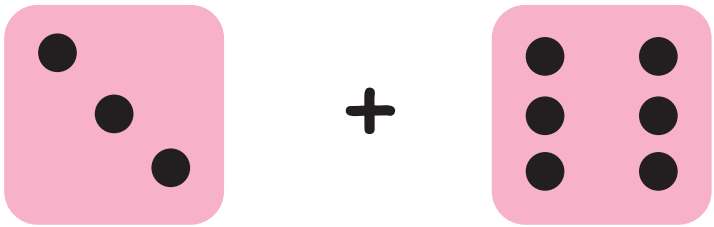