Addition to 10 Using Base Ten Blocks

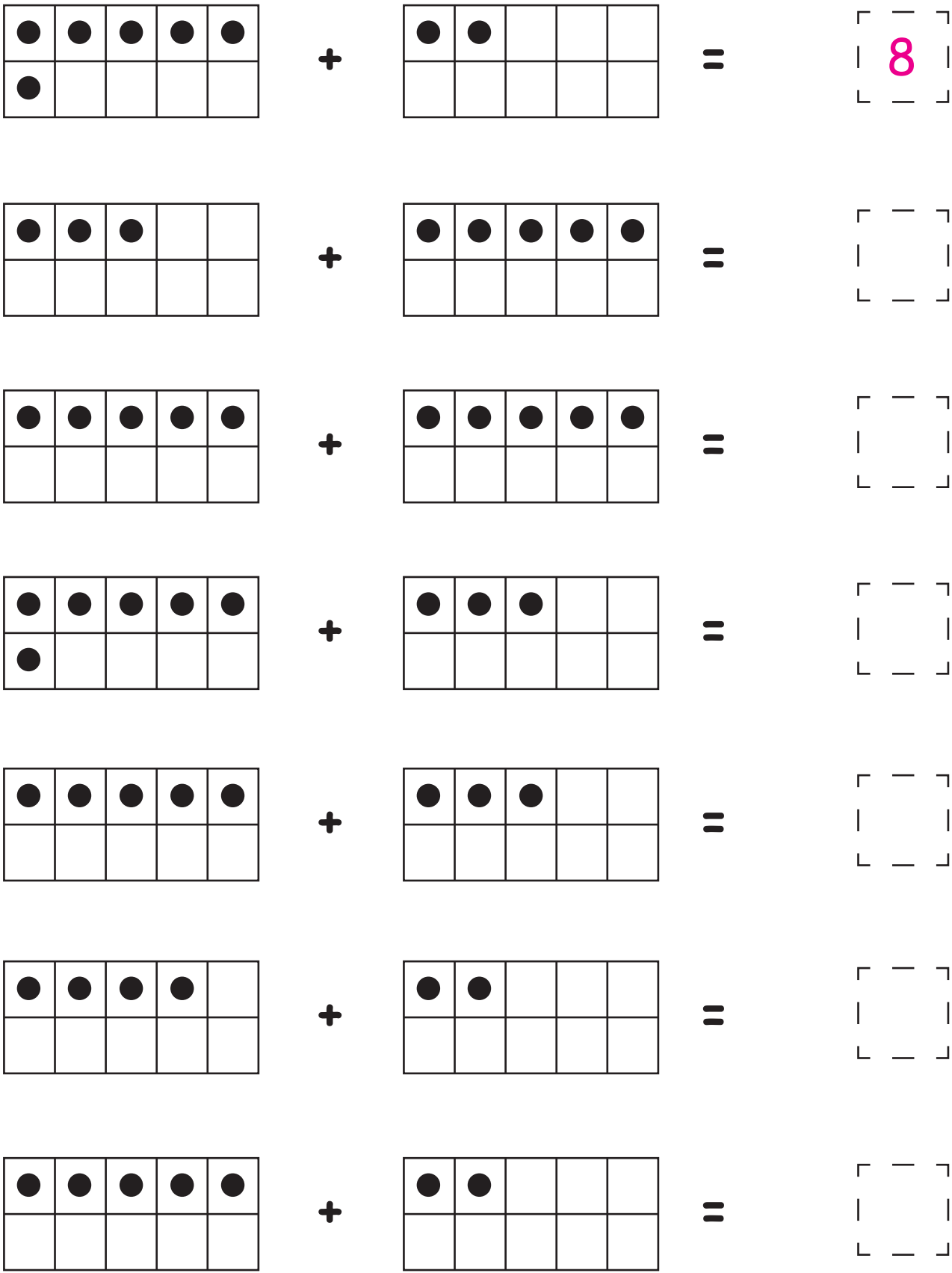

Count the dots in base 10 blocks and get the results.

Brainor Free Teaching Worksheets for Kids