Name: _____

Subtraction by Crossing out Using Shapes

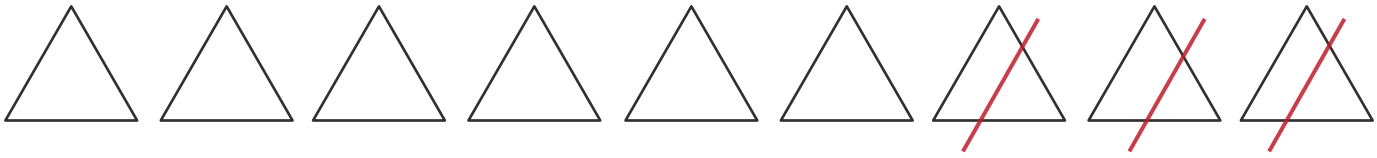

9 - 3 = 6

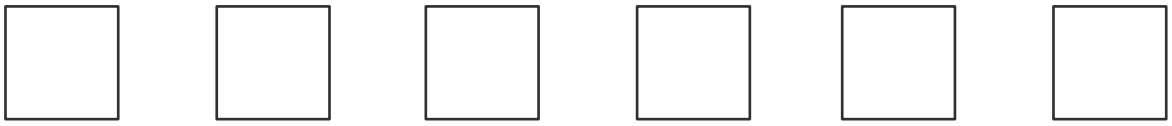

6 - 2 = _____

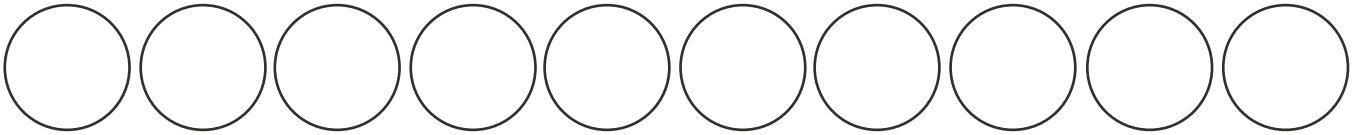

10 - 5 = _____

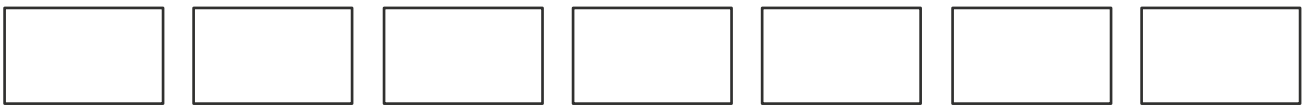

7 - 1 = _____

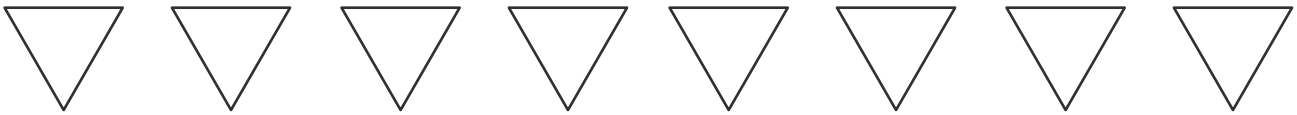

8 - 4 = _____

Brainor Free Teaching Worksheets for Kids