Name: _____

Coloring Circles and Subtraction by Crossing out

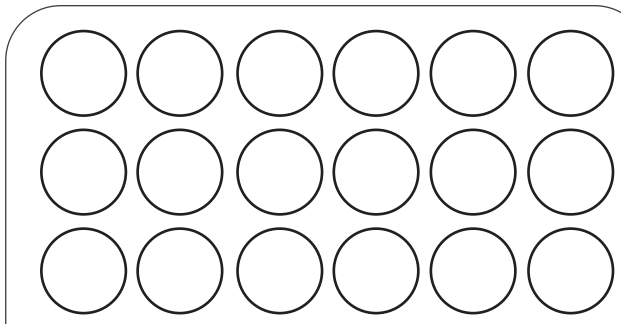

18 - 9 = ☐

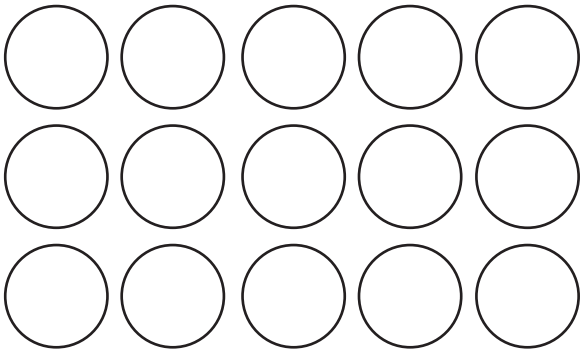

15 - 8 = ☐

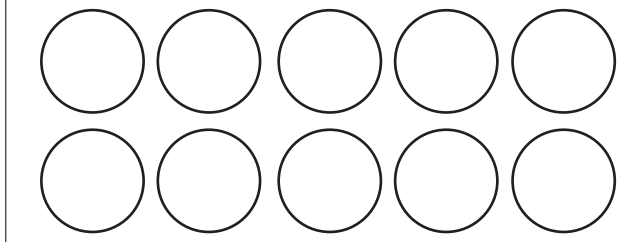

10 - 5 = ☐

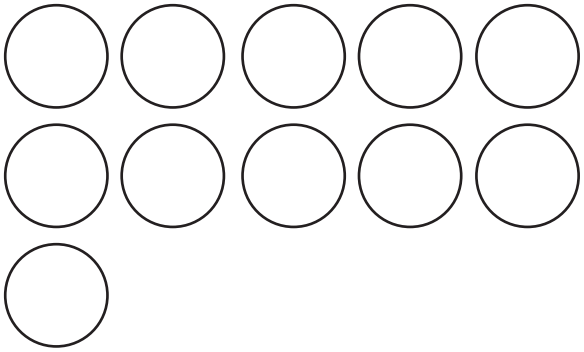

11 - 3 = ☐

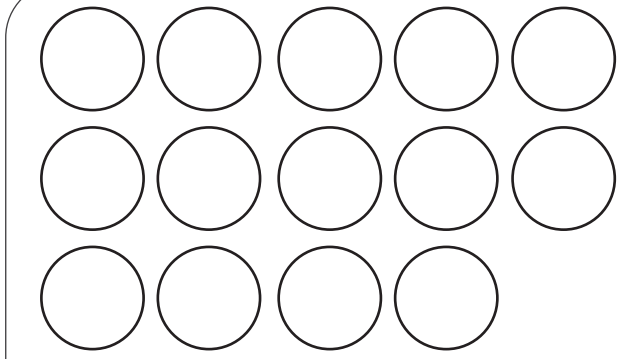

14 - 9 = ☐

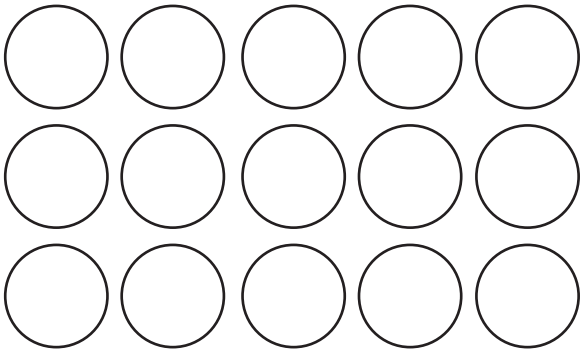

15 - 10 = ☐

Brainor Free Teaching Worksheets for Kids