Name: _____

Subtraction within 20 by Crossing out

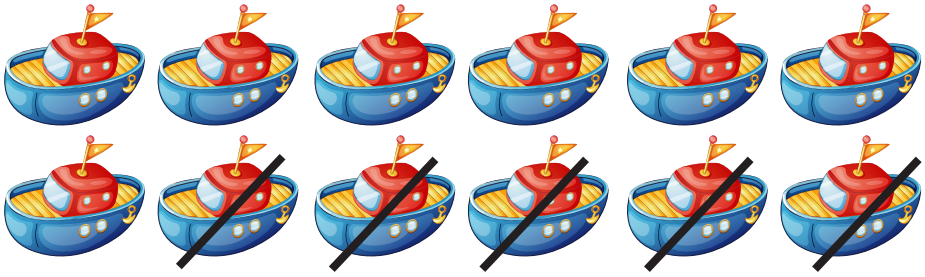

- 5 = 7

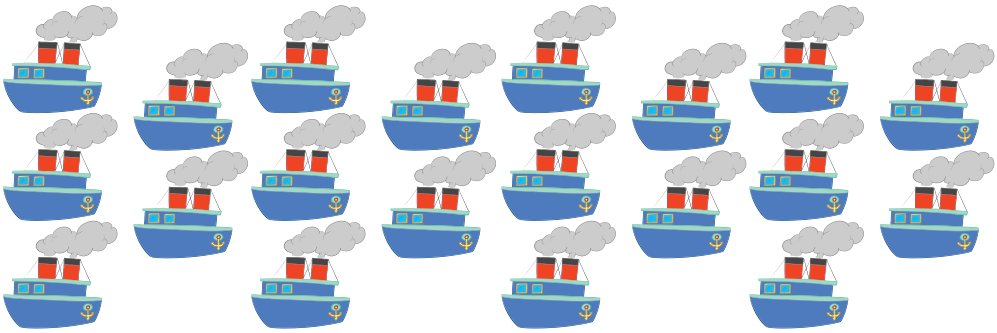

- 12 = ☐

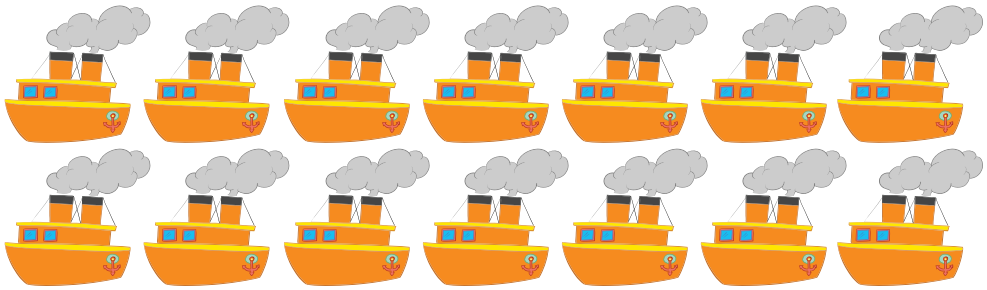

- 8 = ☐

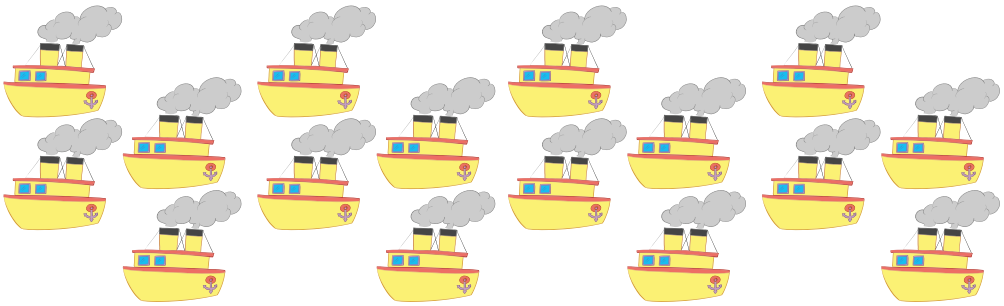

- 6 = ☐

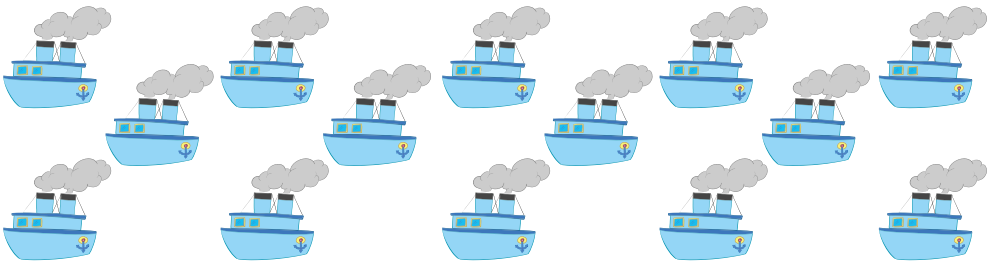

- 5 = ☐

Brainor Free Teaching Worksheets for Kids