Name: _____

Subtraction within 20 by Crossing out

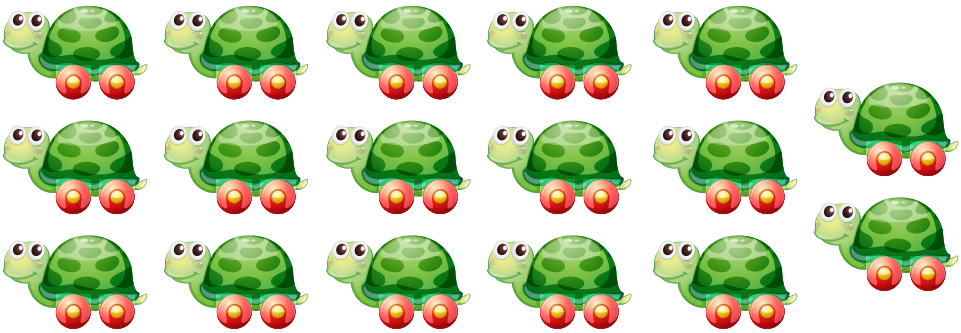

- 10 = ☐

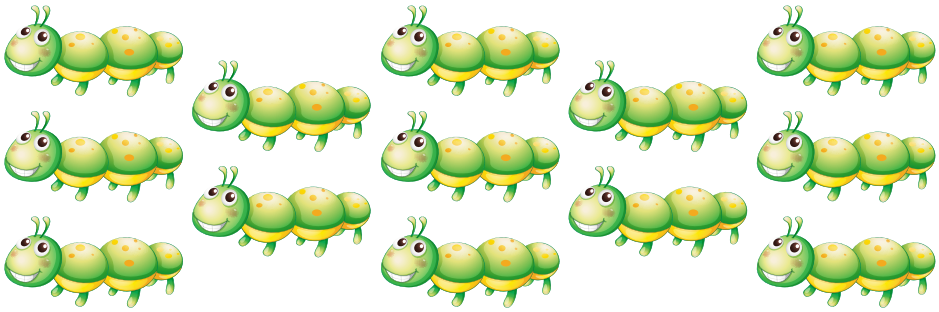

- 4 = ☐

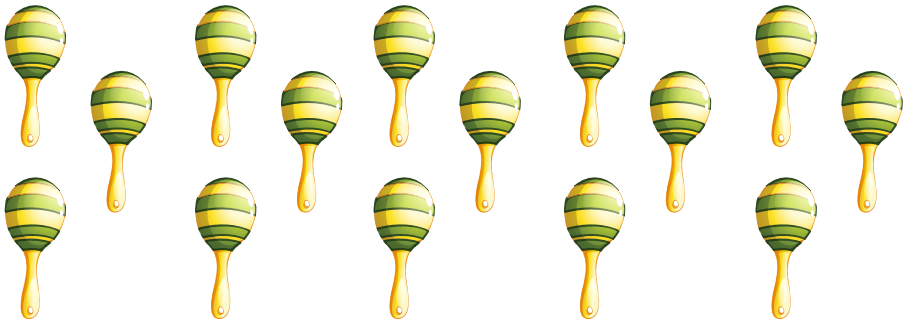

- 8 = ☐

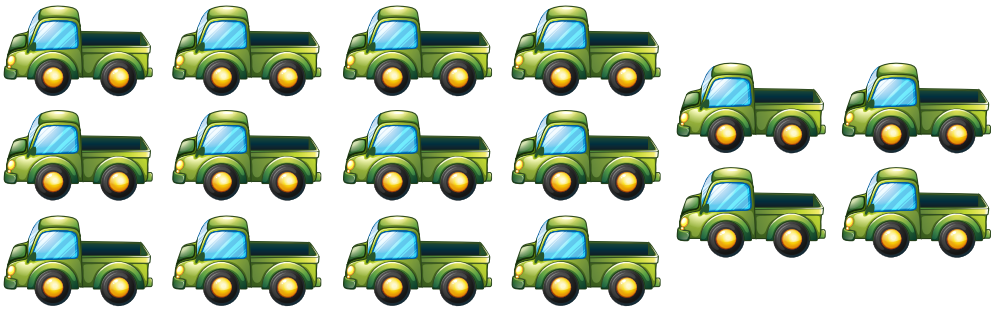

- 6 = ☐

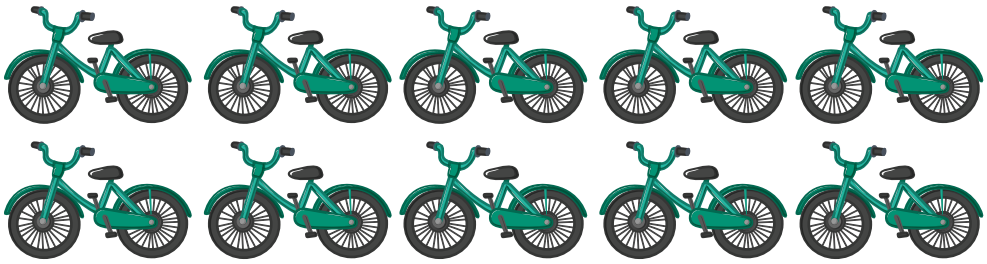

- 3 = ☐

Brainor Free Teaching Worksheets for Kids