Name:

Date:

Counting and Circling Even or Not Even Elements

Count all the elements and circle whether they are even or not.

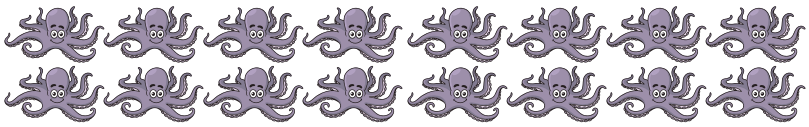

Even or Not Even

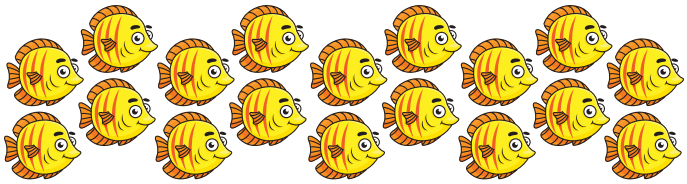

Even or Not Even

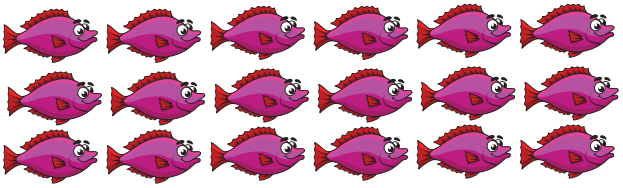

Even or Not Even

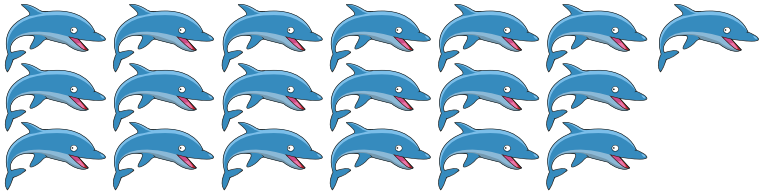

Even or Not Even

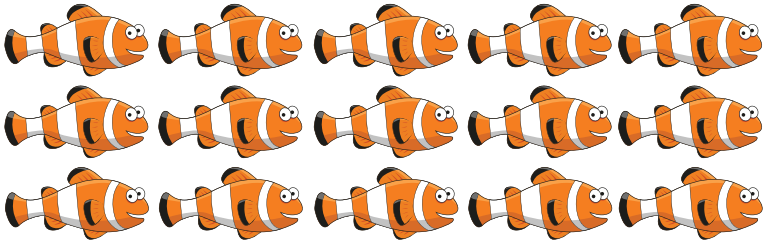

Even or Not Even

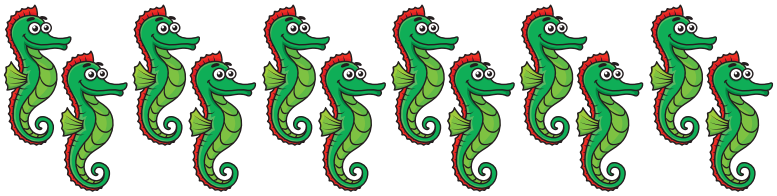

Even or Not Even

2 4 6 8 10 12 14

Brainor Free Teaching Worksheets for Kids