Name:

Date:

Identifying and Circling the Even Numbers

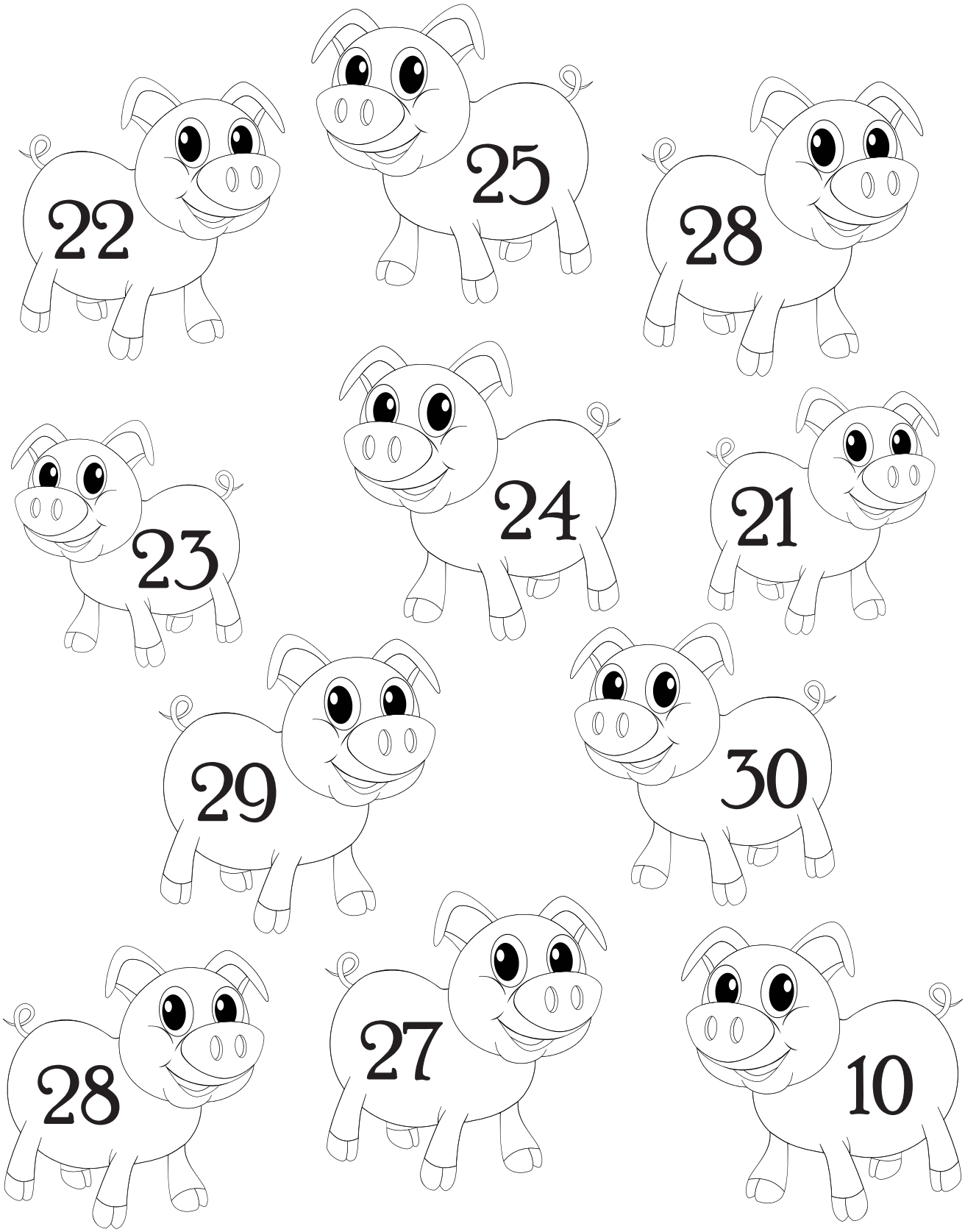

2 4 6 8 10 12 14

Brainor Free Teaching Worksheets for Kids