Date : Name :

Drawing Missing Objects for Making 10

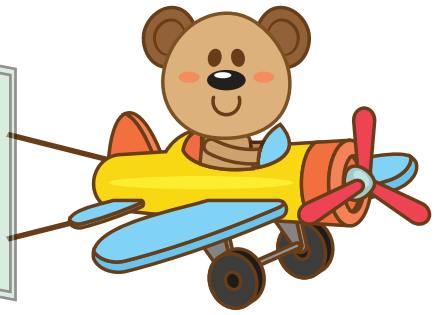

Draw the missing objects and also write the missing addends to match the equation.

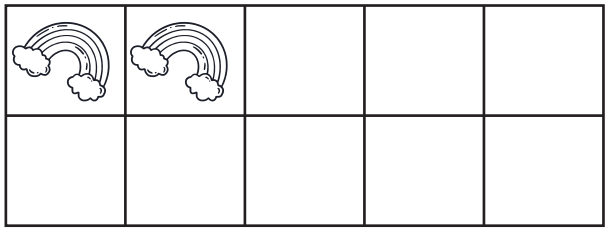

___ + ___ = 10

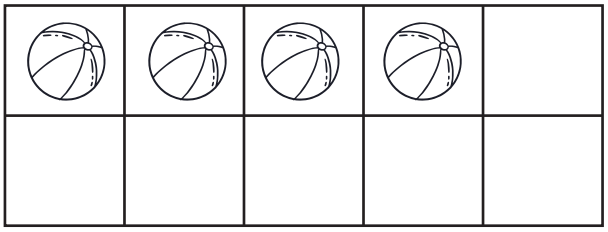

___ + ___ = 10

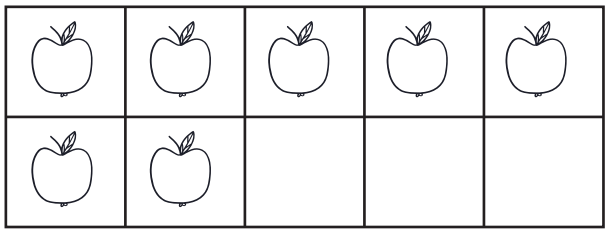

___ + ___ = 10

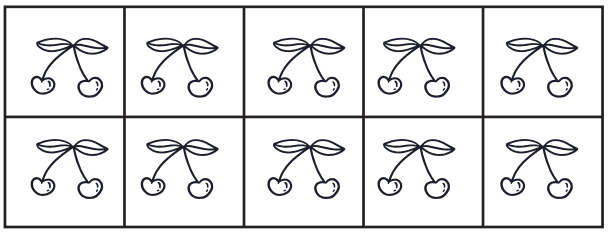

___ + ___ = 10

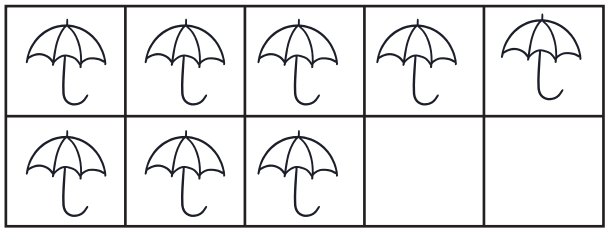

___ + ___ = 10

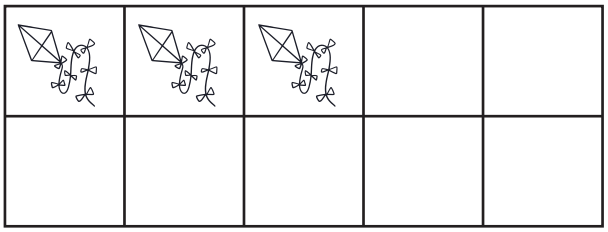

___ + ___ = 10

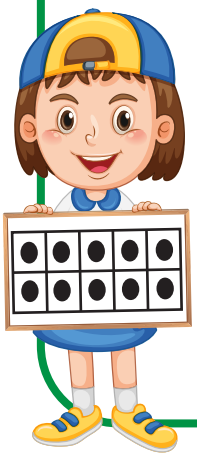

Brainor Free Teaching Worksheets for Kids